Measuring Objects

Math

Name _____ Class _____ Date _____

Cut out the ruler and cards. Use the ruler to measure objects to the **nearest** centimeter and millimeter.

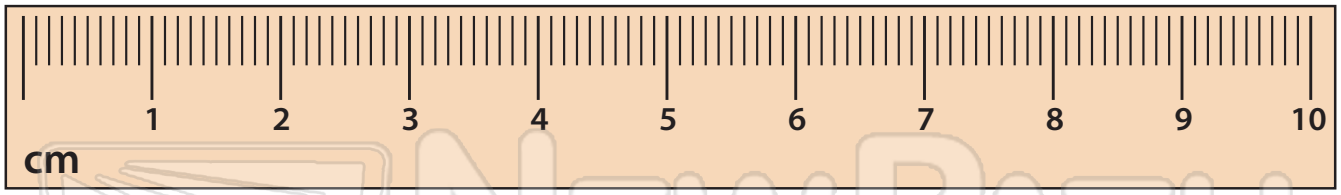

Ruler and objects not to scale.

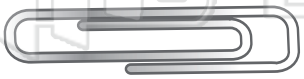

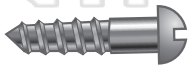

cm _____

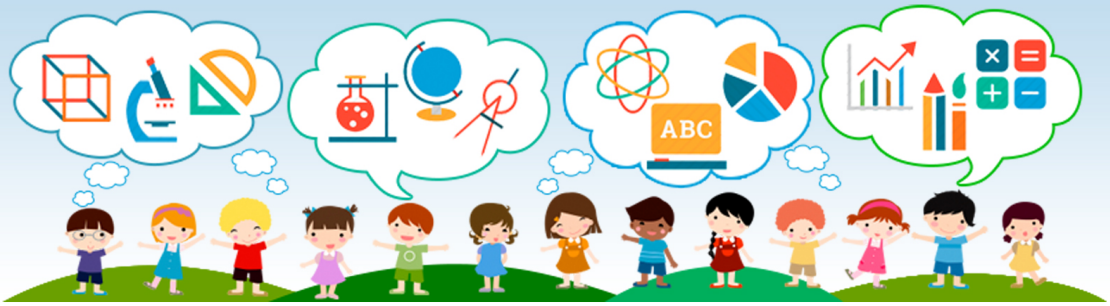

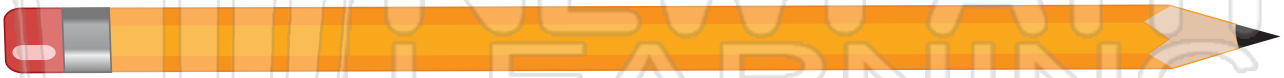

PREVIEW

Please Sign In or Sign Up to download the printable version of this worksheet

cm _____

cm = _____ mm = _____

cm = _____ mm = _____

© Copyright NewPath Learning. All Rights Reserved. Permission is granted for the purchaser to print copies for non-commercial educational purposes only. Visit us at www.NewPathWorksheets.com

Measuring Objects

Math

Name _____ Class _____ Date _____

Cut out the ruler and cards. Use the ruler to measure objects to the **nearest** centimeter and millimeter.

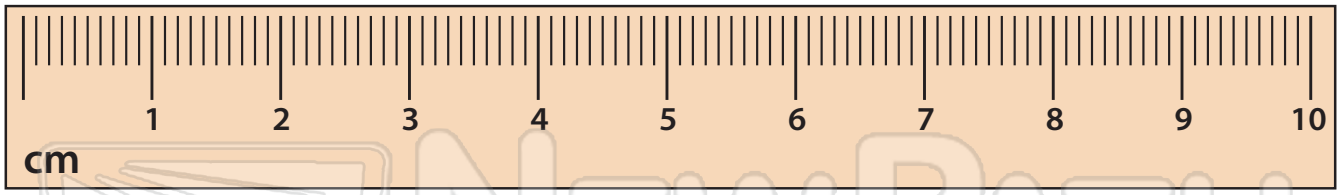

Ruler and objects not to scale.

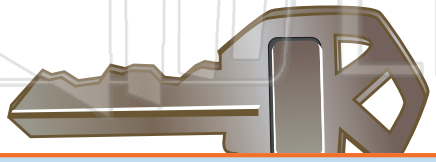

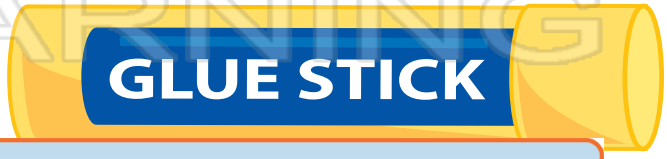

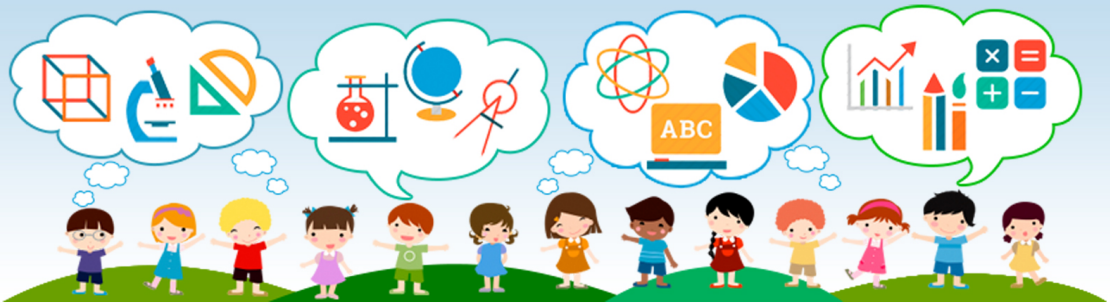

cm _____

cm _____

PREVIEW

Please Sign In or Sign Up to download the printable version of this worksheet

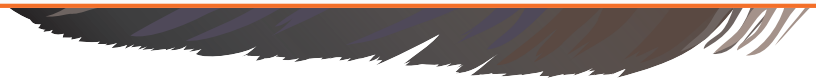

cm = _____ mm = _____

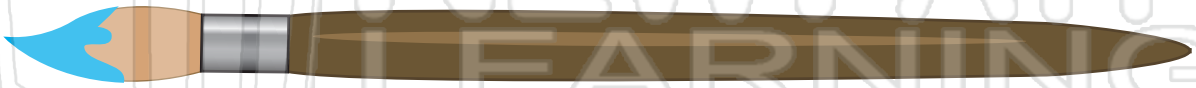

cm = _____ mm = _____

© Copyright NewPath Learning. All Rights Reserved. Permission is granted for the purchaser to print copies for non-commercial educational purposes only. Visit us at www.NewPathWorksheets.com

Measuring Objects - Answer Key

Math

Name _____ Class _____ Date _____

Cut out the ruler and cards. Use the ruler to measure objects to the **nearest** centimeter and millimeter.

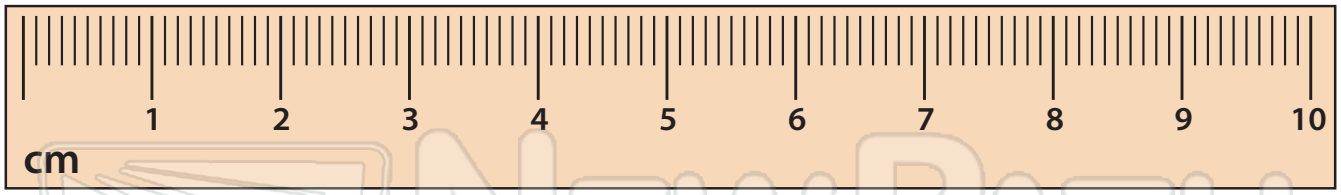

Ruler and objects not to scale.

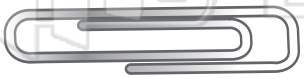

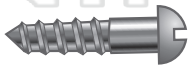

cm _____

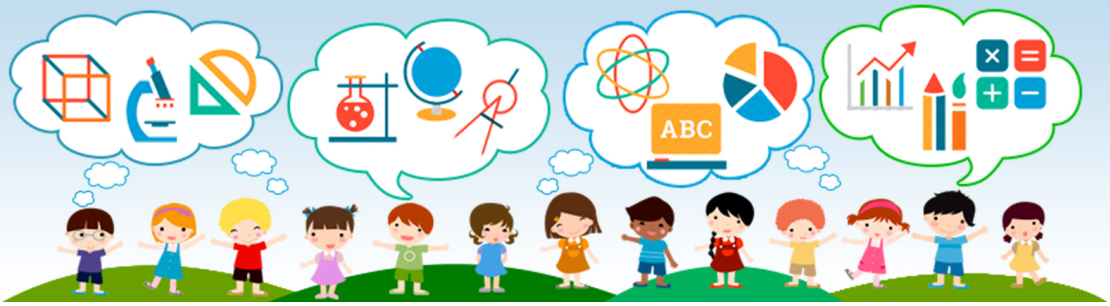

PREVIEW

Please Sign In or Sign Up to download the printable version of this worksheet

cm _____

cm = 8 mm = 78

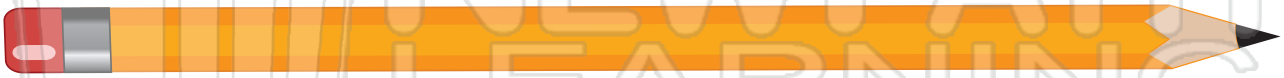

cm = 10 mm = 99

© Copyright NewPath Learning. All Rights Reserved. Permission is granted for the purchaser to print copies for non-commercial educational purposes only. Visit us at www.NewPathWorksheets.com

Measuring Objects - Answer Key

Math

Name _____ Class _____ Date _____

Cut out the ruler and cards. Use the ruler to measure objects to the **nearest** centimeter and millimeter.

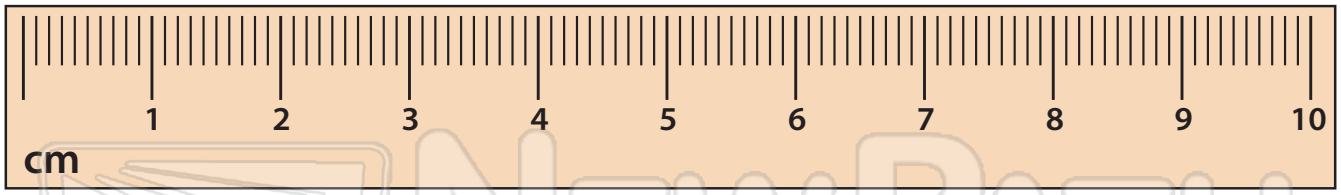

Ruler and objects not to scale.

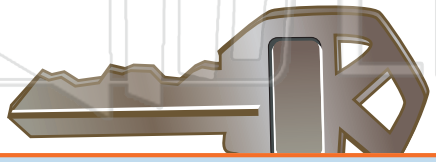

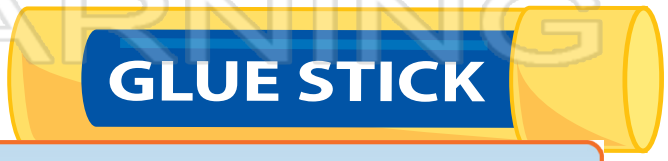

cm

cm

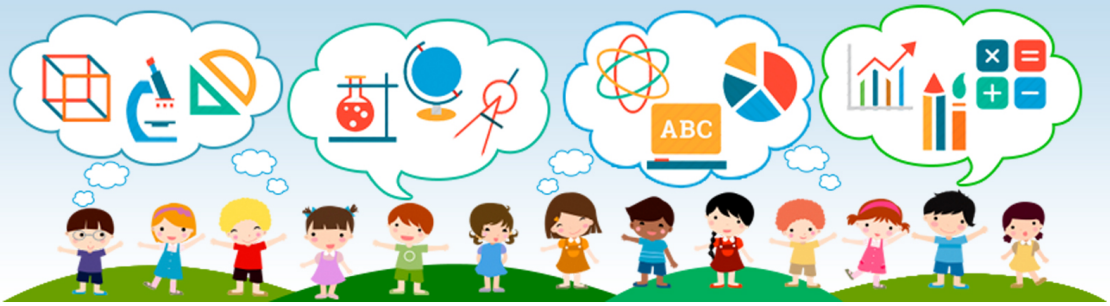

PREVIEW

Please Sign In or Sign Up to download the printable version of this worksheet

cm = 8 mm = 83

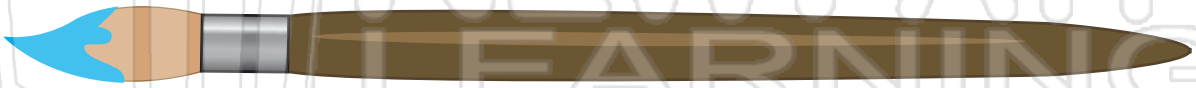

cm = 9 mm = 92

© Copyright NewPath Learning. All Rights Reserved. Permission is granted for the purchaser to print copies for non-commercial educational purposes only. Visit us at www.NewPathWorksheets.com