Digital Time and Clock Face

Math

Name _____ Class _____ Date _____

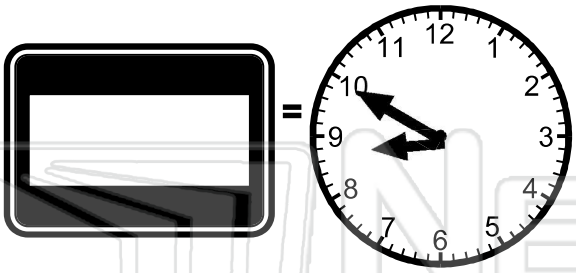

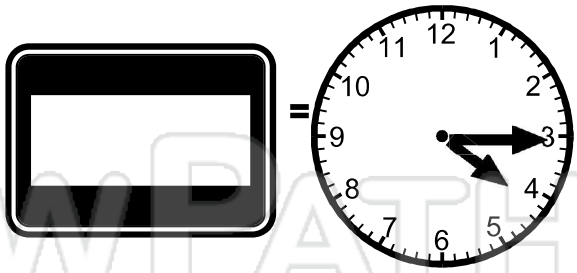

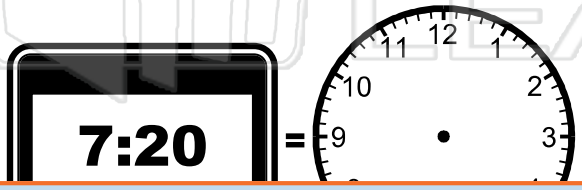

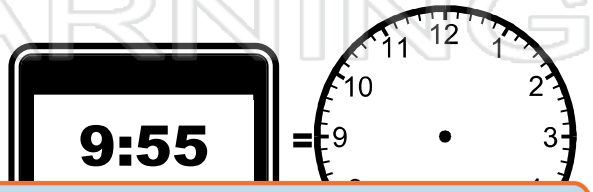

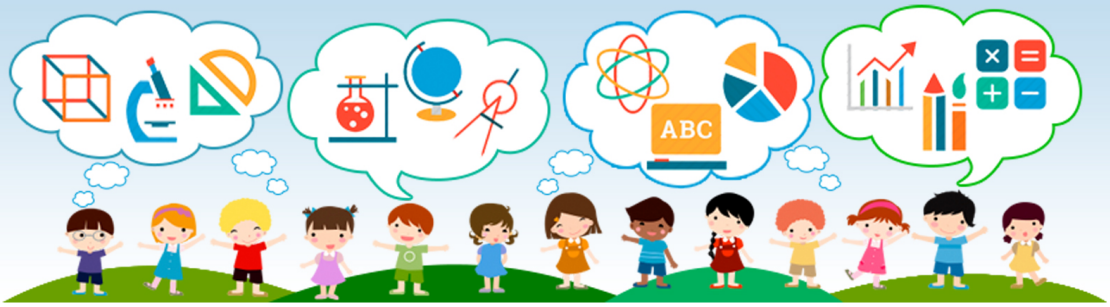

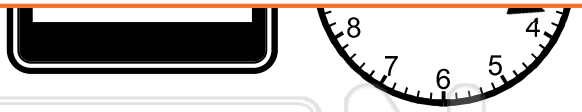

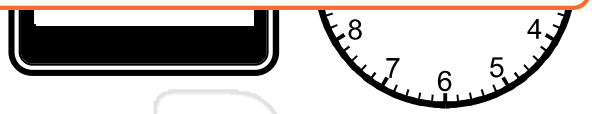

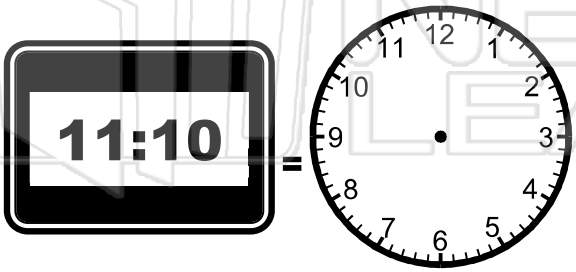

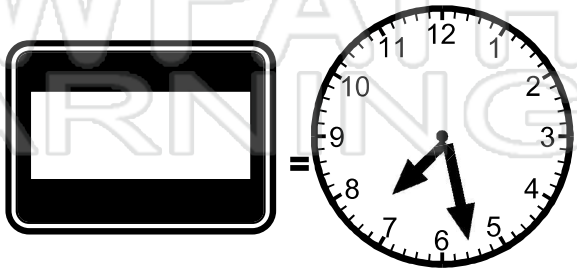

- **Fill in the corresponding times on these clock faces.**

PREVIEW

Please Sign In or Sign Up to download the printable version of this worksheet

© Copyright NewPath Learning. All Rights Reserved. Permission is granted for the purchaser to make copies for non-commercial educational purposes only. Visit us at www.newpathworksheets.com

Digital Time and Clock Face

Math

Name _____ Class _____ Date _____

- **Fill in the corresponding times on these clock faces.**

8:50 =

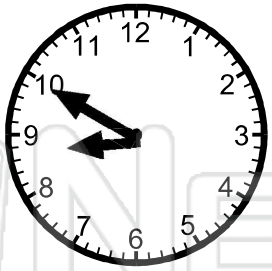

4:15 =

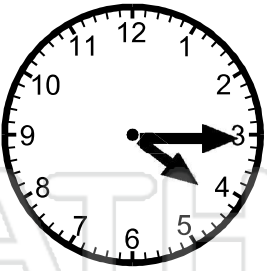

7:20 =

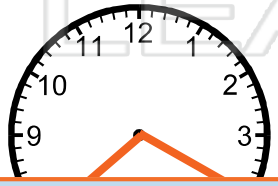

9:55 =

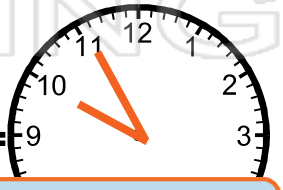

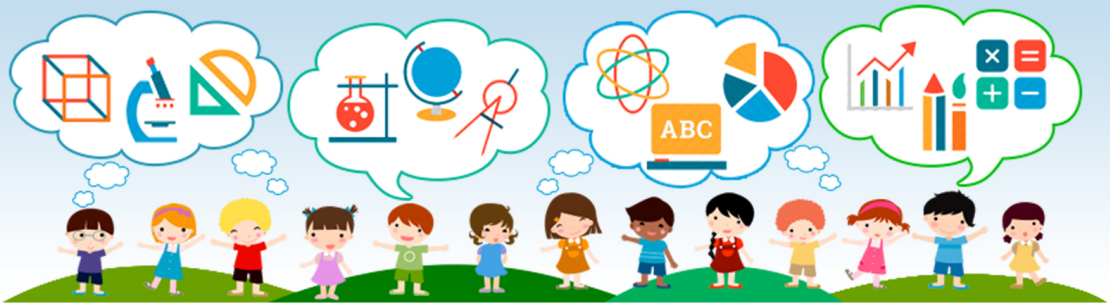

PREVIEW

Please Sign In or Sign Up to download the printable version of this worksheet

11:10 =

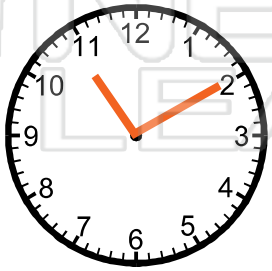

7:28 =

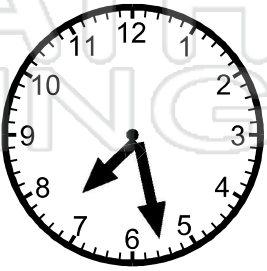

© Copyright NewPath Learning. All Rights Reserved. Permission is granted for the purchaser to make copies for non-commercial educational purposes only. Visit us at www.newpathworksheets.com