Merry Christmas Shapes Count

Math

Name _____ Class _____ Date _____

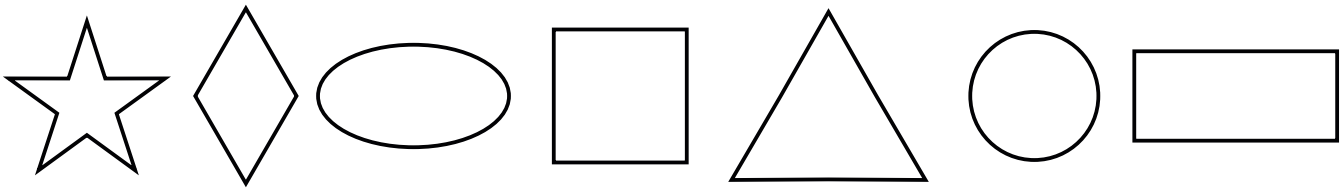

Find and count how many of each shape is on the snowflake. Write the number in the shapes below.

_____

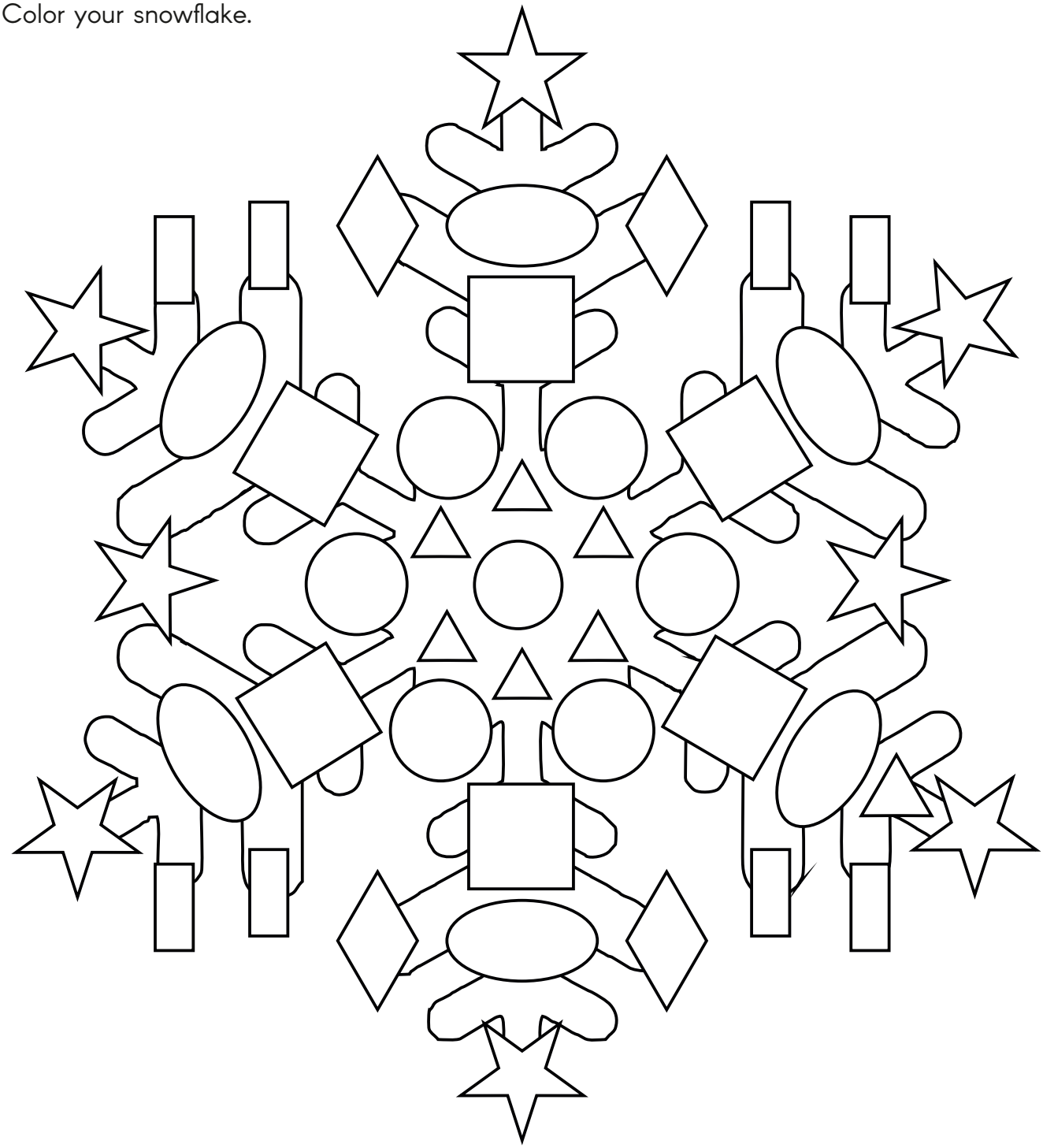

Color your snowflake.

© Copyright NewPath Learning. All Rights Reserved. Permission is granted for the purchaser to print copies for non-commercial educational purposes only. Visit us at www.NewPathWorksheets.com

Merry Christmas Shapes Count

Math

ANSWER KEY

Find and count how many of each shape is on the snowflake. Write the number in the shapes below.

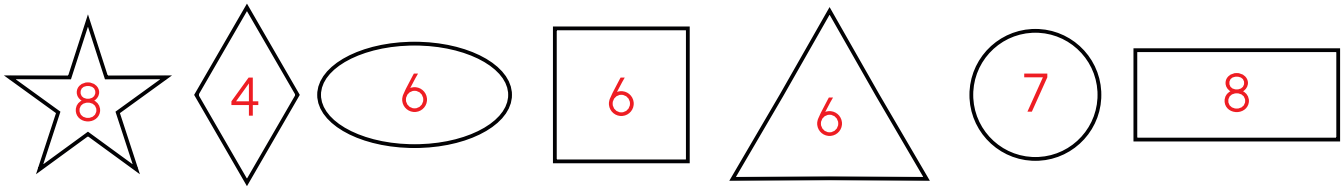

Color your snowflake.

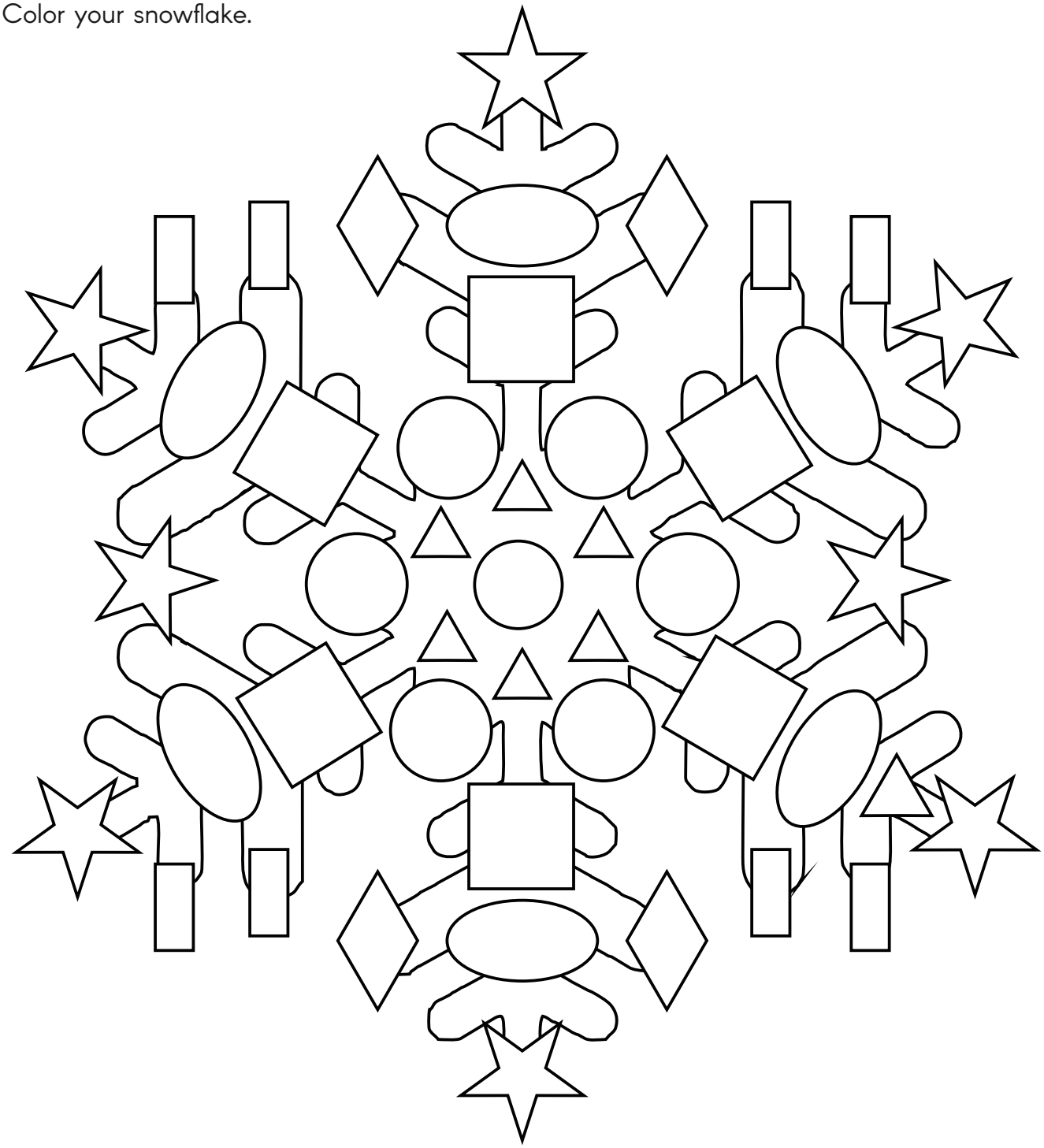

© Copyright NewPath Learning. All Rights Reserved. Permission is granted for the purchaser to print copies for non-commercial educational purposes only. Visit us at www.NewPathWorksheets.com