Addition and Subtraction

Math

Name _____ Date _____

You can write a number sentence like this:

2 + 3 = 5

We use **+** when we add groups together.

We use **=** to mean the same as, or equal to.

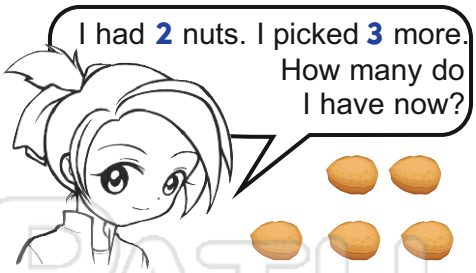

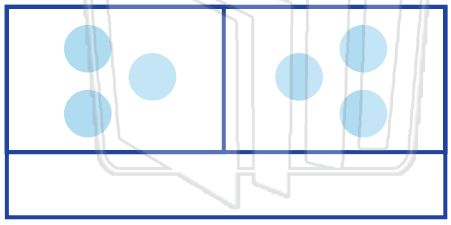

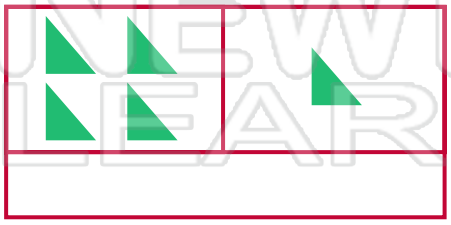

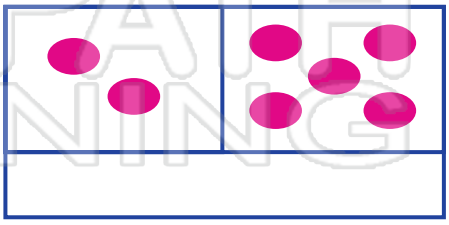

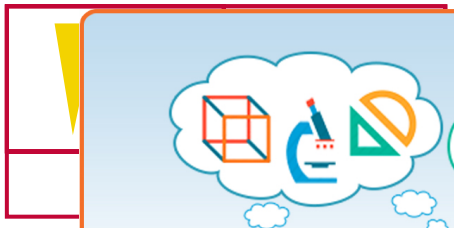

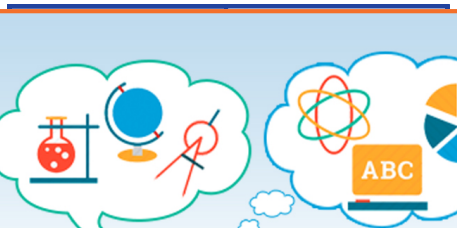

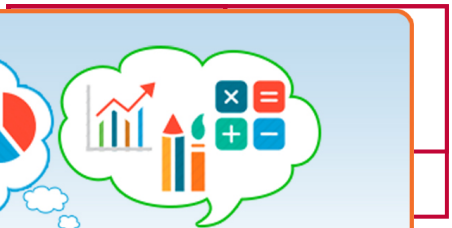

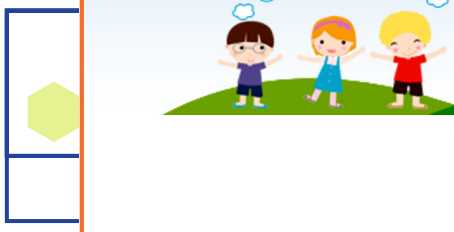

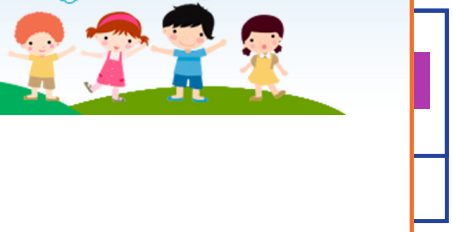

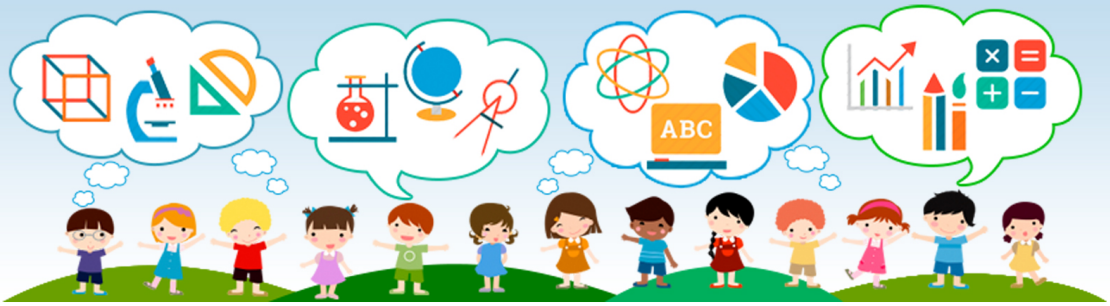

Write number sentences for these:

PREVIEW

Please Sign In or Sign Up to download the printable version of this worksheet

We u
show

Look
away

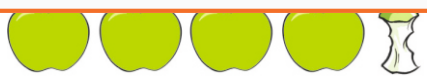

5 – 1 = 4

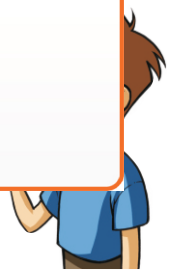

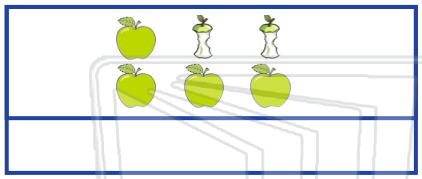

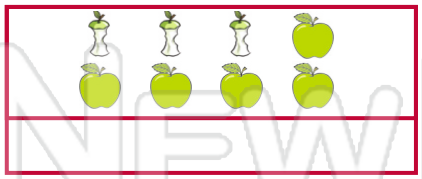

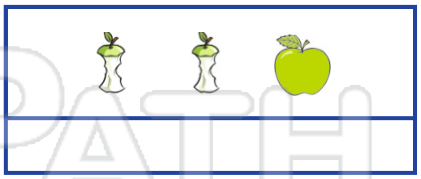

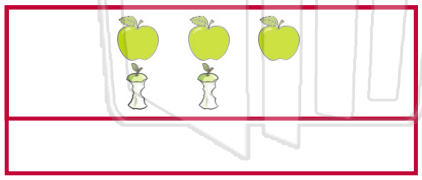

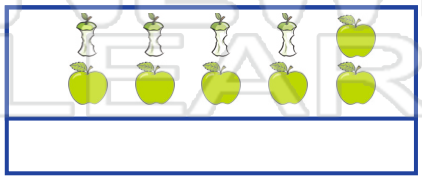

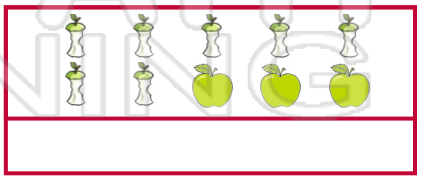

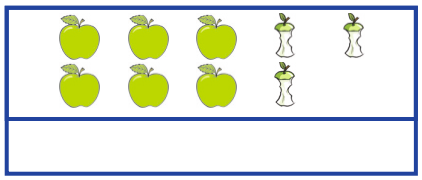

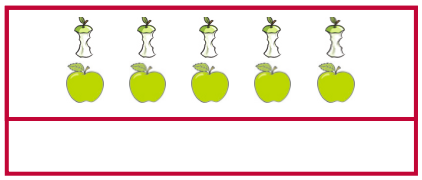

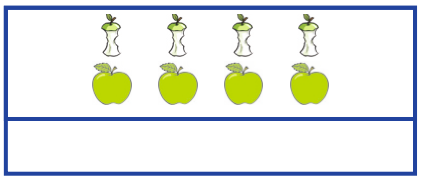

Addition and Subtraction - Answer Key

Math

Name _____ Date _____

You can write a number sentence like this:

2 + 3 = 5

We use **+** when we add groups together.

We use **=** to mean the same as, or equal to.

Write number sentences for these:

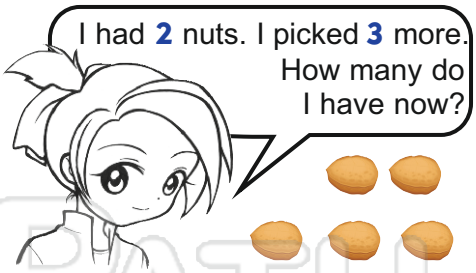

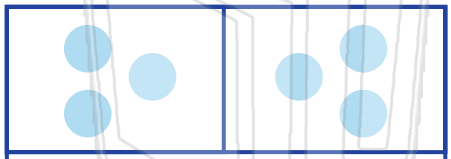

3 + 3 = 6

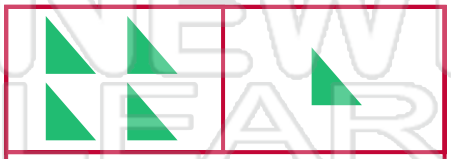

4 + 1 = 5

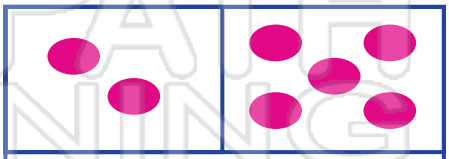

2 + 5 = 7

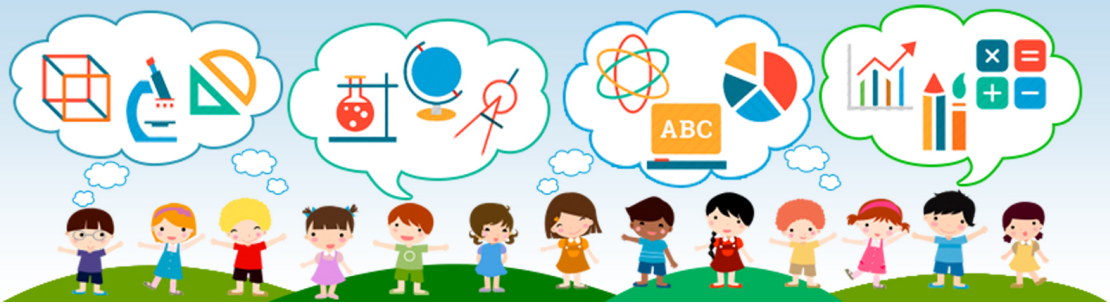

PREVIEW

Please Sign In or Sign Up to download the printable version of this worksheet

We u

show

Look

away

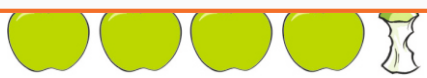

5 – 1 = 4

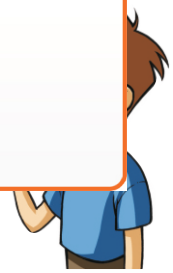

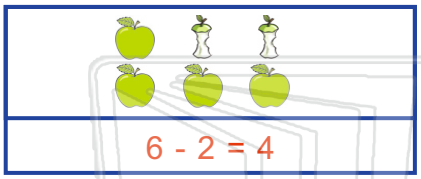

6 - 2 = 4

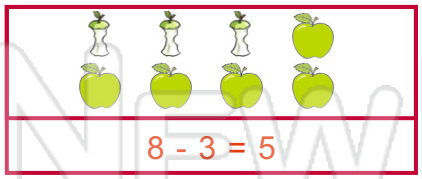

8 - 3 = 5

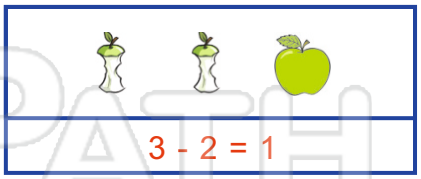

3 - 2 = 1

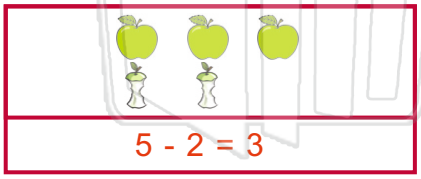

5 - 2 = 3

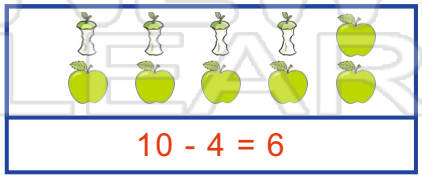

10 - 4 = 6

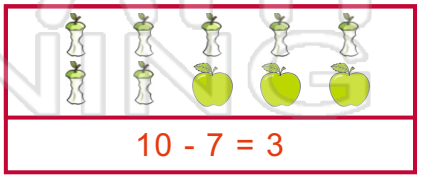

10 - 7 = 3

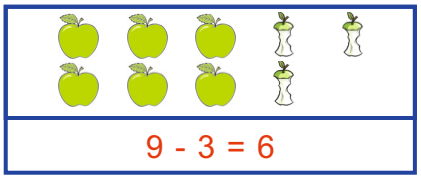

9 - 3 = 6

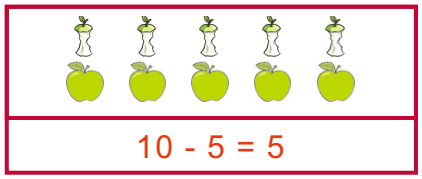

10 - 5 = 5

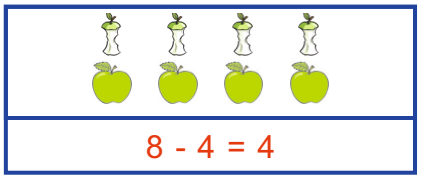

8 - 4 = 4