Area

Math

Name _____ Class _____ Date _____

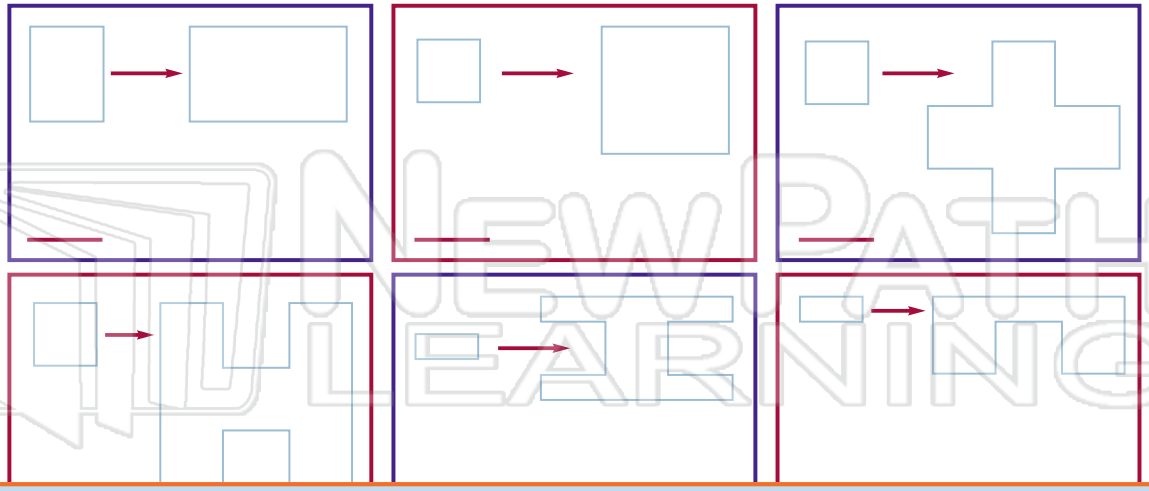

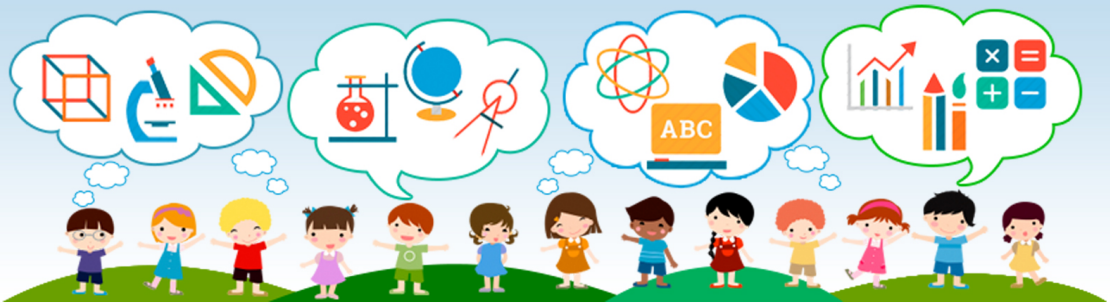

Estimate how many small shapes are needed to cover the area of the bigger shape.

PREVIEW

Please Sign In or Sign Up to download the printable version of this worksheet

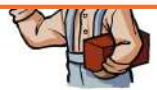

How many bricks did the builder need for this wall? _____

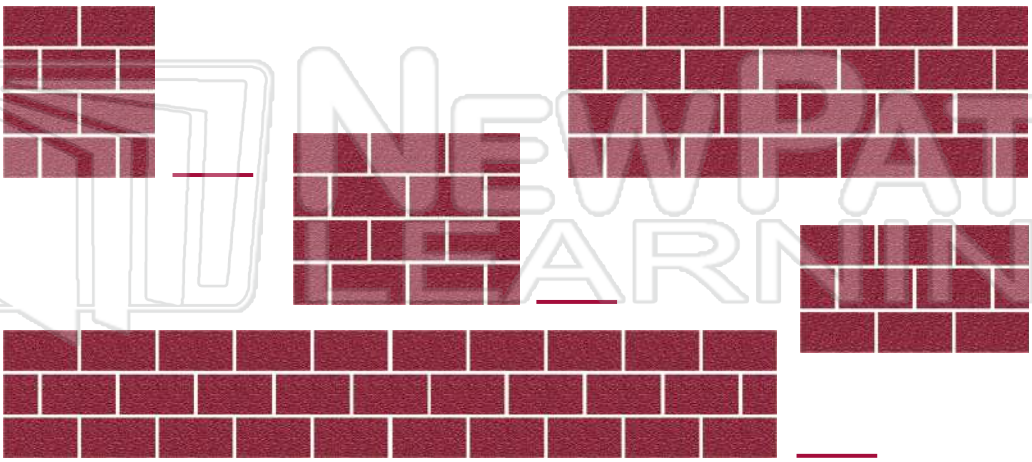

How many bricks are needed to make these walls?

© Copyright NewPath Learning. All Rights Reserved. Permission is granted for the purchaser to print copies for non-commercial educational purposes only. Visit us at www.NewPathWorksheets.com

Area

Math

ANSWER KEY

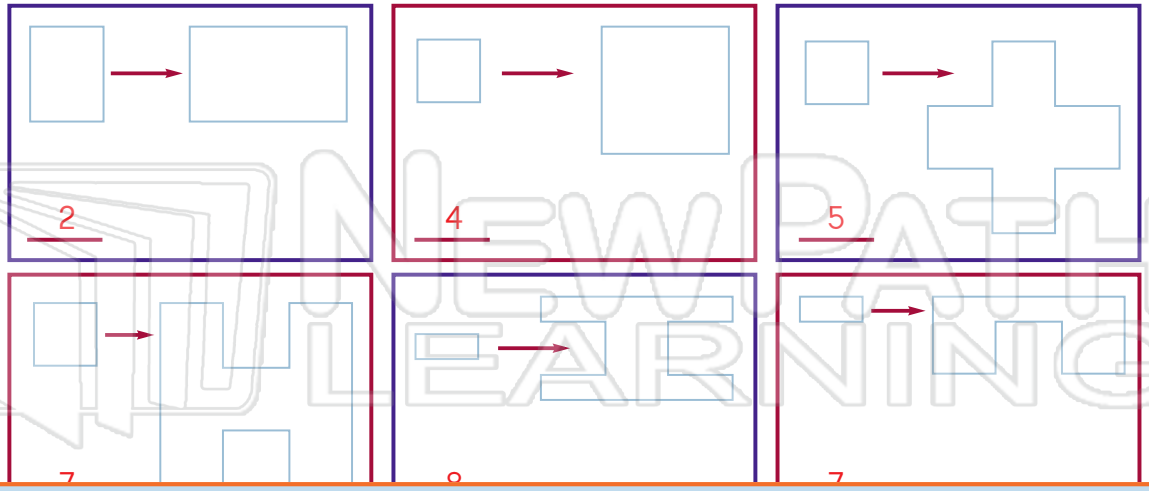

Estimate how many small shapes are needed to cover the area of the bigger shape.

2 4 5

7 8 7

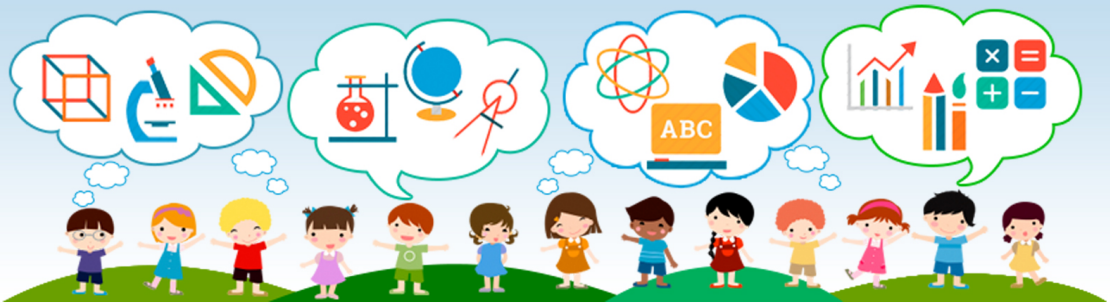

PREVIEW

Please Sign In or Sign Up to download the printable version of this worksheet

How many bricks did the builder need for this wall? _____

How many bricks are needed to make these walls?

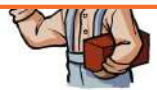

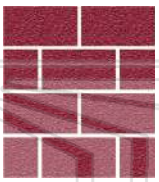

8

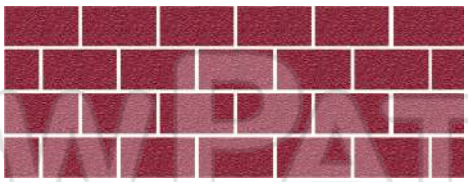

24

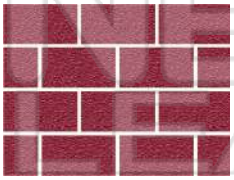

12

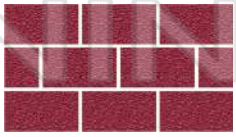

9

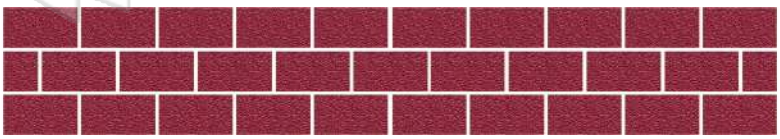

30

© Copyright NewPath Learning. All Rights Reserved. Permission is granted for the purchaser to print copies for non-commercial educational purposes only. Visit us at www.NewPathWorksheets.com