Position

Math

Name _____ Class _____ Date _____

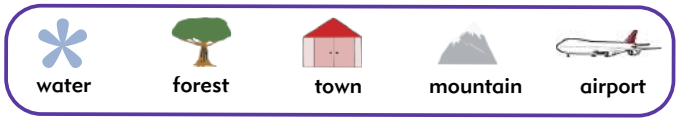

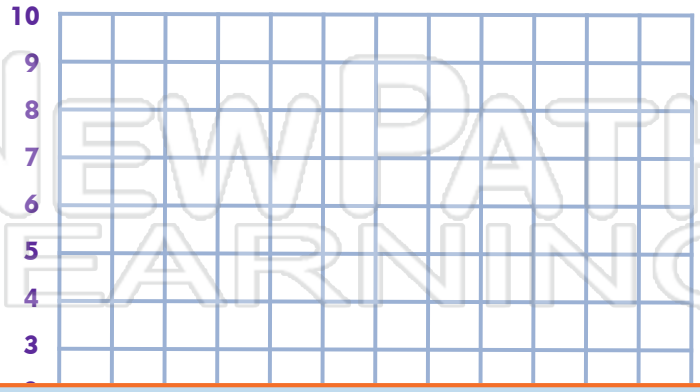

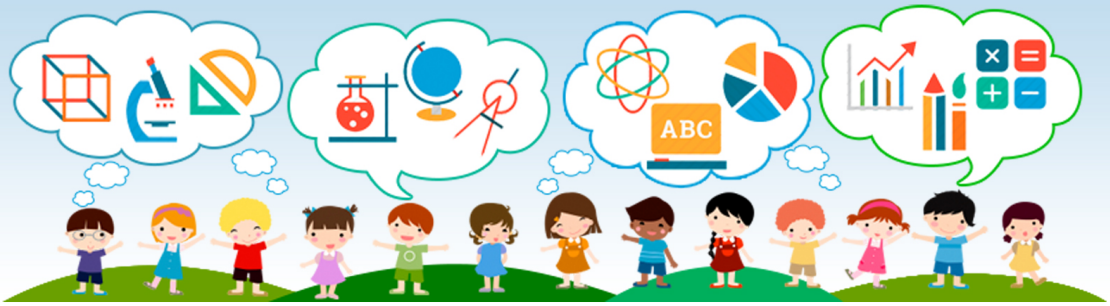

This is a key.
Each symbol represents a real object.
Use the key to draw symbols on the map at these coordinates.

Water: B8, J6, I3, G1, K7, J4, C7, H2, B7, J5, C8, L8

Forest: K6, C4, A5, B3, A7, J2, A3, A6, K3, A4, B5, K2

Mountains: A9, J9, K8, H9, I8, C10, J10, I9, K9, L6, B9, L10

Airports: E1, C5, D7, E6

PREVIEW

Please Sign In or Sign Up to download the printable version of this worksheet

Juanne	_____	Phil	_____
Kelsey	_____	Marie	_____
Pete	_____	Toni	_____
Lori	_____	Sky	_____
Calem	_____	Jake	_____
Teddy	_____	Rudi	_____
Cleo	_____	Kyle	_____
Dennis	_____	Kris	_____

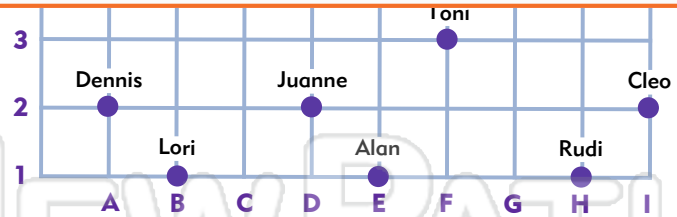

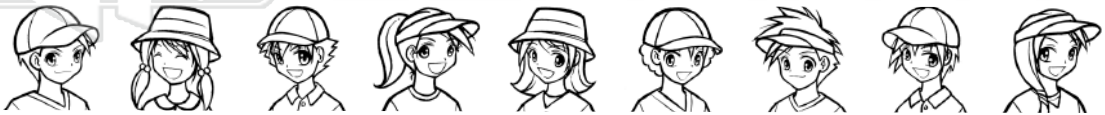

Before they started the game, more people came wanting to play. Draw and label their positions on the grid.

Logan	Daisy	Harry	Tayla	Bella	Isaac	Jordy	Brad	Codey
D5	F1	B3	I4	E7	G2	A6	H5	E4

© Copyright NewPath Learning. All Rights Reserved. Permission is granted for the purchaser to print copies for non-commercial educational purposes only. Visit us at www.NewPathWorksheets.com

Position

Math

ANSWER KEY

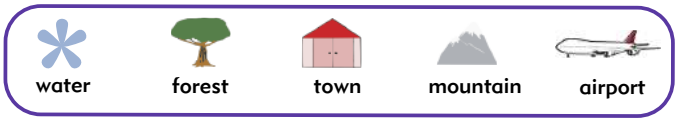

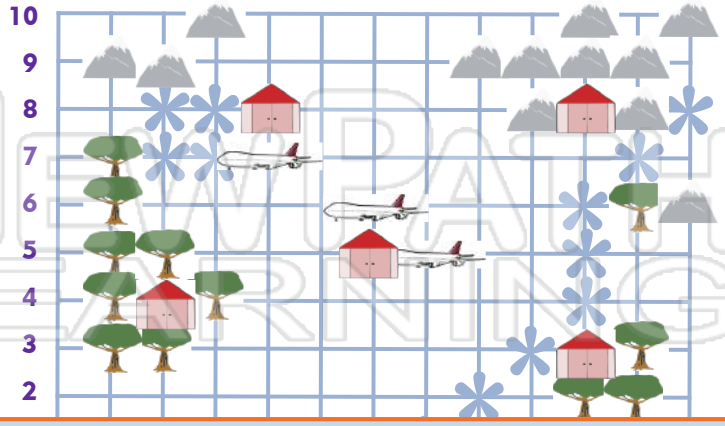

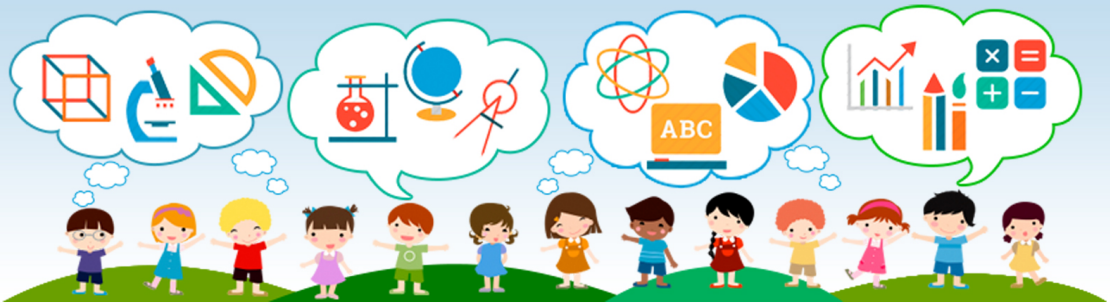

This is a key.
Each symbol represents a real object.
Use the key to draw symbols on the map at these coordinates.

Water: B8, J6, I3, G1, K7, J4, C7, H2, B7, J5, C8, L8

Forest: K6, C4, A5, B3, A7, J2, A3, A6, K3, A4, B5, K2

Mountains: A9, J9, K8, H9, I8, C10, J10, I9, K9, L6, B9, L10

Airports E1, G5, D7, F6,

PREVIEW

Please Sign In or Sign Up to download the printable version of this worksheet

Kelsey	H6	Marie	A4
Pete	B6	Toni	F3
Lori	B1	Sky	I5
Calem	F5	Jake	A7
Teddy	C7	Rudi	H1
Cleo	I2	Kyle	E6
Dennis	A2	Kris	C4

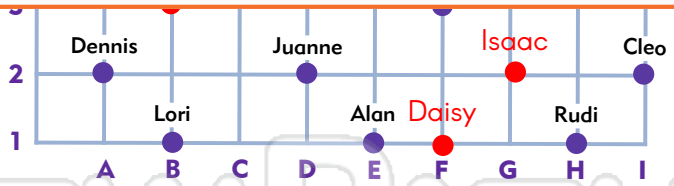

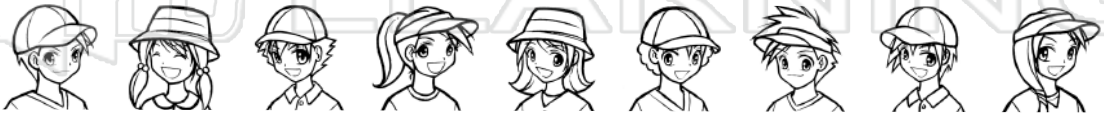

Before they started the game, more people came wanting to play. Draw and label their positions on the grid.

Logan	Daisy	Harry	Tayla	Bella	Isaac	Jordy	Brad	Codey
D5	F1	B3	I4	E7	G2	A6	H5	E4

© Copyright NewPath Learning. All Rights Reserved. Permission is granted for the purchaser to print copies for non-commercial educational purposes only. Visit us at www.NewPathWorksheets.com