Clocks - Going Digital

Math

Name _____ Class _____ Date _____

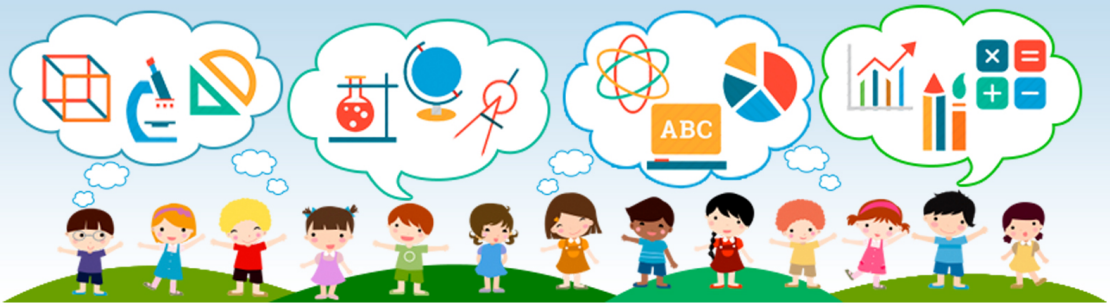

- **Complete these pairs of clocks so that each pair shows the same time.**

3 : 30 =

=

=

=

=

=

PREVIEW

Please Sign In or Sign Up to download the printable version of this worksheet

© Copyright NewPath Learning. All Rights Reserved. Permission is granted for the purchaser to make copies for non-commercial educational purposes only. Visit us at www.newpathworksheets.com

VClocks - Going Digital

Math

Name _____ Class _____ Date _____

- **Complete these pairs of clocks so that each pair shows the same time.**

3 : 30 =

9:55 =

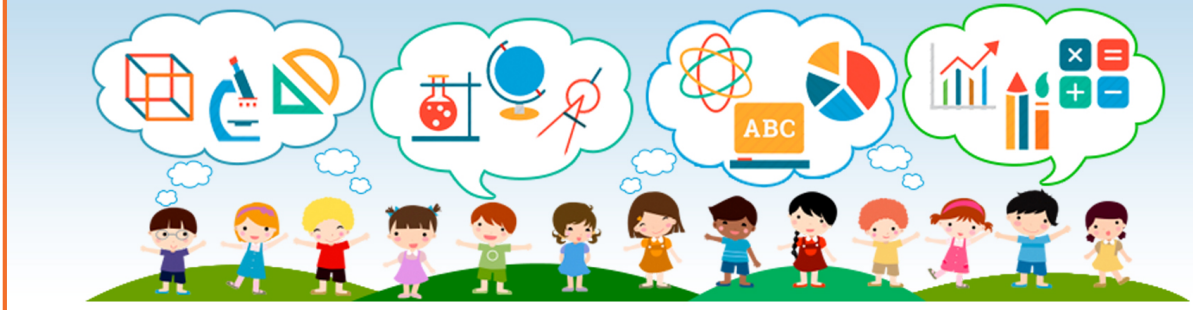

PREVIEW

Please Sign In or Sign Up to download the printable version of this worksheet

5:00 =

9 : 27 =

7:55 =

7:45 =

© Copyright NewPath Learning. All Rights Reserved. Permission is granted for the purchaser to make copies for non-commercial educational purposes only. Visit us at www.newpathworksheets.com