Ordering Fractions

Math

Name_____ Class_____ Date_____

1 Order these fractions from **least to greatest**.

$\frac{2}{4}$ $\frac{1}{4}$ $\frac{3}{4}$

A $\frac{1}{4}$ $\frac{2}{4}$ $\frac{3}{4}$

B $\frac{3}{4}$ $\frac{2}{4}$ $\frac{1}{4}$

C $\frac{4}{2}$ $\frac{1}{4}$ $\frac{3}{4}$

2 $\frac{2}{5}$ is greater than $\frac{4}{5}$

A true
B false

3 $\frac{2}{8}$? $\frac{4}{16}$

4 Order these fractions from **least to greatest**.

$\frac{2}{7}$ $\frac{3}{21}$

A $\frac{3}{21}$ $\frac{8}{42}$ $\frac{2}{7}$

5

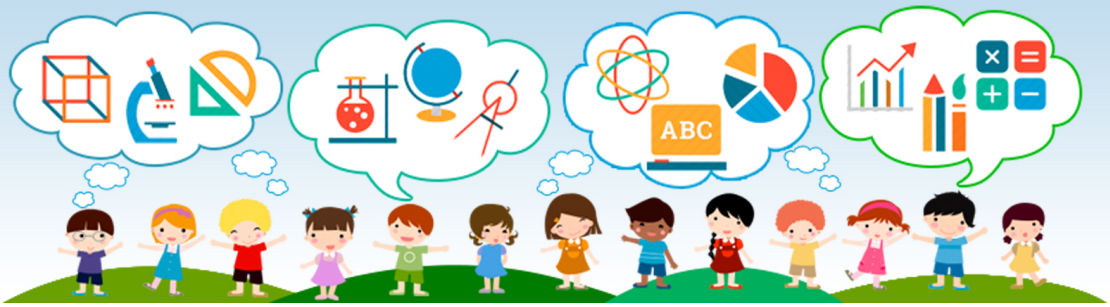

PREVIEW

Please Sign In or Sign Up to download the printable version of this worksheet

7

B $\frac{7}{12}$ $\frac{1}{3}$ $\frac{10}{24}$

C $\frac{1}{3}$ $\frac{10}{24}$ $\frac{7}{12}$

A TRUE **B** FALSE

9 $\frac{2}{3}$? $\frac{1}{2}$

A >
B <
C =

10 Order these fractions from **least to greatest**.

$\frac{2}{15}$ $\frac{4}{60}$ $\frac{5}{6}$

A $\frac{5}{6}$ $\frac{4}{60}$ $\frac{2}{15}$

B $\frac{2}{15}$ $\frac{5}{5}$ $\frac{4}{60}$

C $\frac{4}{60}$ $\frac{2}{15}$ $\frac{5}{6}$

© Copyright NewPath Learning. All Rights Reserved. Permission is granted for the purchaser to print copies for non-commercial educational purposes only. Visit us at www.NewPathWorksheets.com

Ordering Fractions

Math

Name_____ Class_____ Date_____

1

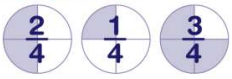

Order these fractions from **least to greatest**.

A $\frac{1}{4}$ $\frac{2}{4}$ $\frac{3}{4}$

B $\frac{3}{4}$ $\frac{2}{4}$ $\frac{1}{4}$

C $\frac{4}{2}$ $\frac{1}{4}$ $\frac{3}{4}$

A

2

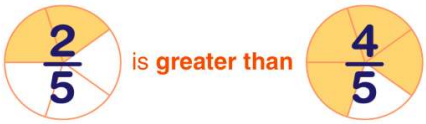

A true
B false

B

3

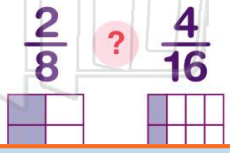

C

4

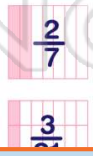

Order these fractions from **least to greatest**.

A $\frac{3}{21}$ $\frac{8}{42}$ $\frac{2}{7}$

A

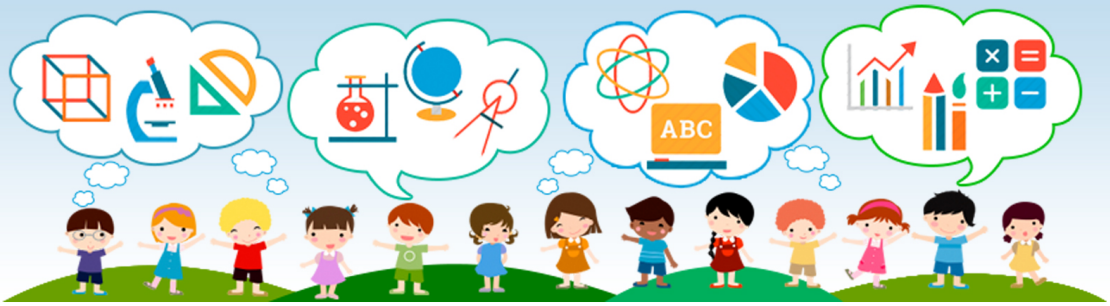

5

A

PREVIEW

Please Sign In or Sign Up to download the printable version of this worksheet

7

B

B $\frac{7}{12}$ $\frac{1}{3}$ $\frac{10}{24}$

C $\frac{1}{3}$ $\frac{10}{24}$ $\frac{7}{12}$

B

A 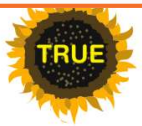

B 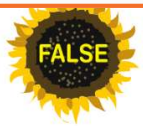

9

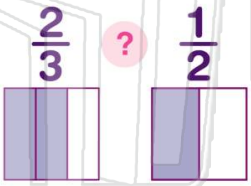

A >
B <
C =

A

10

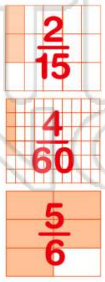

Order these fractions from **least to greatest**.

A $\frac{5}{6}$ $\frac{4}{60}$ $\frac{2}{15}$

B $\frac{2}{15}$ $\frac{5}{5}$ $\frac{4}{60}$

C $\frac{4}{60}$ $\frac{2}{15}$ $\frac{5}{6}$

C

© Copyright NewPath Learning. All Rights Reserved. Permission is granted for the purchaser to print copies for non-commercial educational purposes only. Visit us at www.NewPathWorksheets.com