Percentage

Math

Name_____ Class_____ Date_____

1

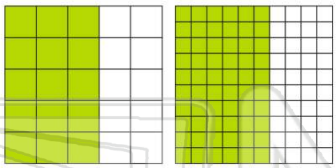

The fraction $\frac{15}{25}$ is equivalent to _____.

A 75%
B 25%
C 60%
D 40%

2

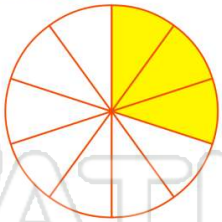

$\frac{3}{10}$ is equivalent to **30%**.

True or false?

A true
B false

3

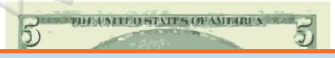

If a girl spent **4** out of **5** dollars, what **percent** of her money did she spend?

A 50%
B 80%

4 While building a house, the workers used **58** of the **100** bricks dropped off by the truck. What **percentage** of the bricks did they use?

5

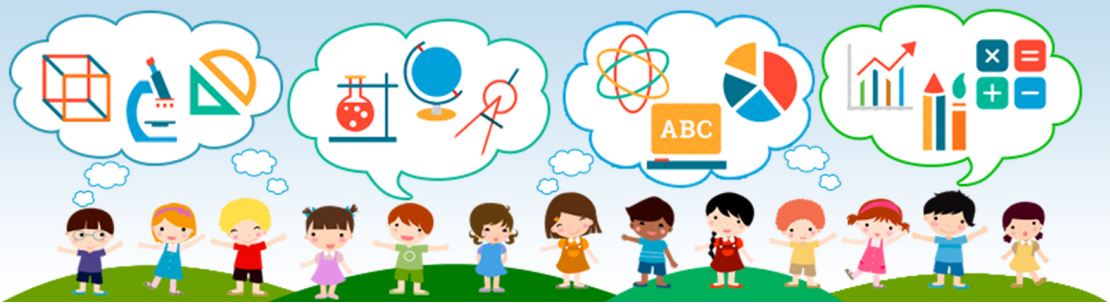

PREVIEW

Please Sign In or Sign Up to download the printable version of this worksheet

7

A true
B false

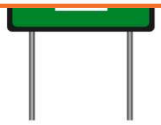

B false

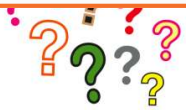

9

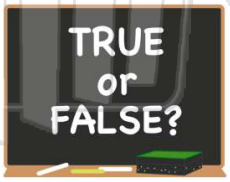

$\frac{7}{25} = \frac{4}{100} = 4\%$

A true
B false

10

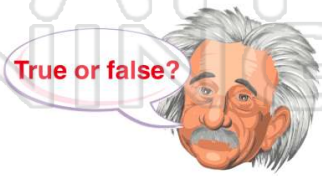

$88\% = \frac{88}{100} = \frac{22}{25}$

A true
B false

© Copyright NewPath Learning. All Rights Reserved. Permission is granted for the purchaser to print copies for non-commercial educational purposes only. Visit us at www.NewPathWorksheets.com

Percentage

Math

Name_____ Class_____ Date_____

1

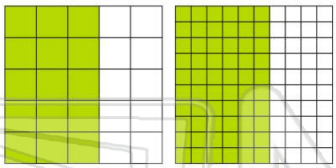

The fraction $\frac{15}{25}$ is equivalent to _____.

A 75%
B 25%
C 60%
D 40%

C

2

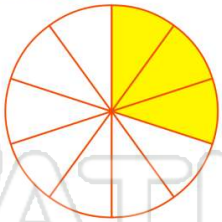

$\frac{3}{10}$ is equivalent to **30%**.

True or false?

A true
B false

A

3

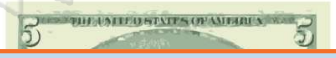

If a girl spent **4** out of **5** dollars, what **percent** of her money did she spend?

A 50%
B 80%

B

4 While building a house, the workers used **58** of the **100** bricks dropped off by the truck. What **percentage** of the bricks did they use?

C

5

A

7

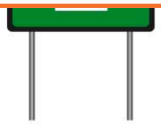

A true
B false

B

B false

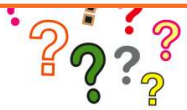

9 $\frac{7}{25} = \frac{4}{100} = 4\%$

A true
B false

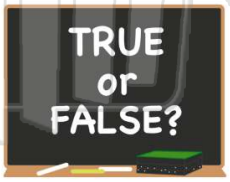

B

10 $88\% = \frac{88}{100} = \frac{22}{25}$

A true
B false

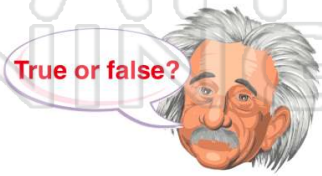

A

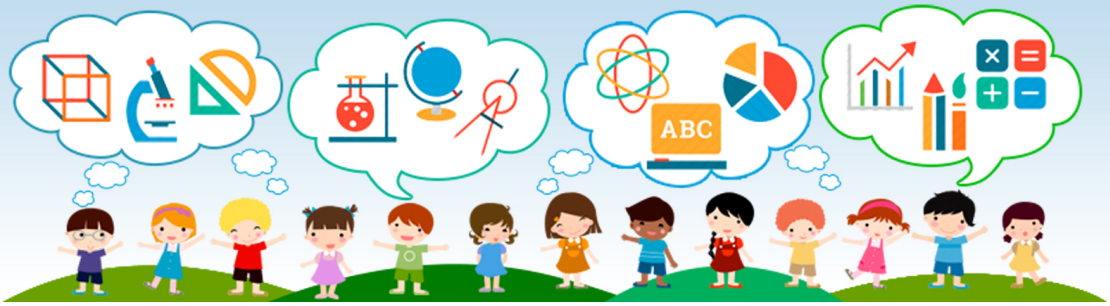

PREVIEW

Please Sign In or Sign Up to download the printable version of this worksheet

© Copyright NewPath Learning. All Rights Reserved. Permission is granted for the purchaser to print copies for non-commercial educational purposes only. Visit us at www.NewPathWorksheets.com