Graphing Inequalities

Math

Name _____ Class _____ Date _____

On an inequality graph, an **open circle** is used for greater than (>) and less than (<). A **filled circle** is used for greater than or equal to (≥) and less than or equal to (≤).

Graph each inequality on the number line with a red pencil or crayon.

a.

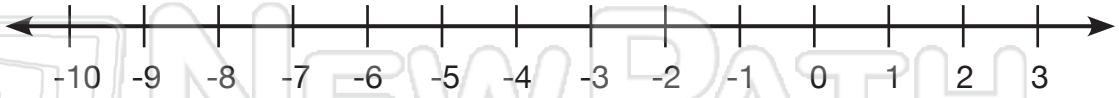

$i > -5$

b. $a \leq 16 + 3$

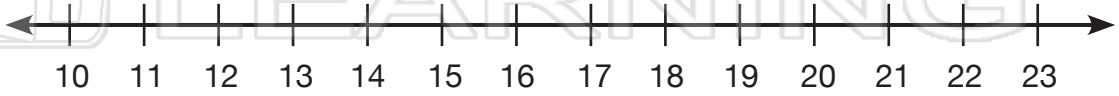

c. 1

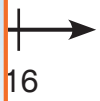

d. c

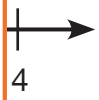

e. 9

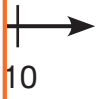

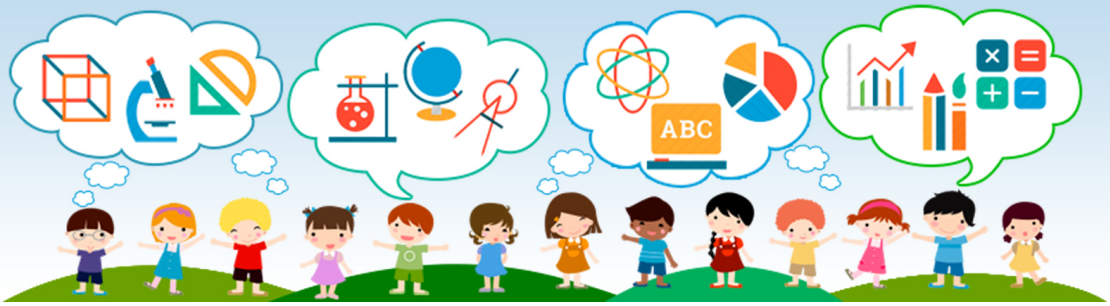

PREVIEW

Please Sign In or Sign Up to download the printable version of this worksheet

f.

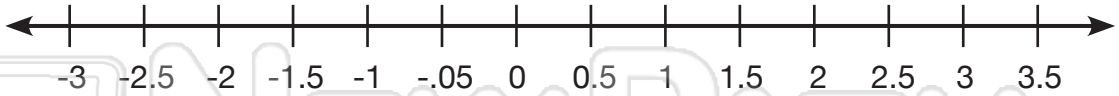

$b > -0.5$

g.

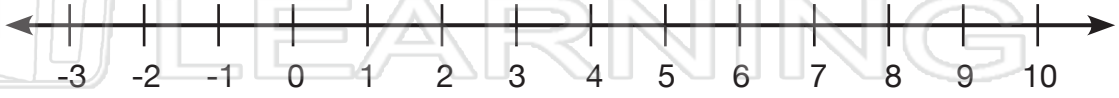

$10 - 8 \leq s$

© Copyright NewPath Learning. All Rights Reserved. Permission is granted for the purchaser to print copies for non-commercial educational purposes only. Visit us at www.NewPathWorksheets.com

Graphing Inequalities - Answer Key

Math

Name _____ Class _____ Date _____

On an inequality graph, an **open circle** is used for greater than (>) and less than (<). A **filled circle** is used for greater than or equal to (≥) and less than or equal to (≤).

Graph each inequality on the number line with a red pencil or crayon.

a.

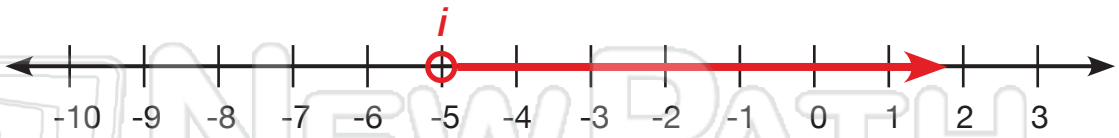

$i > -5$

b. $a \leq 16 + 3$

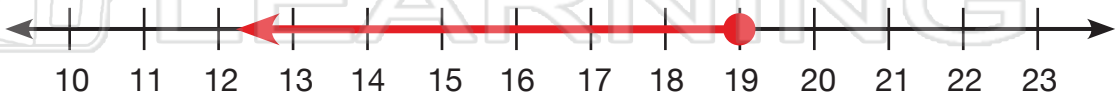

c. 1

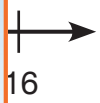

d. c

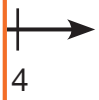

e. 9

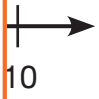

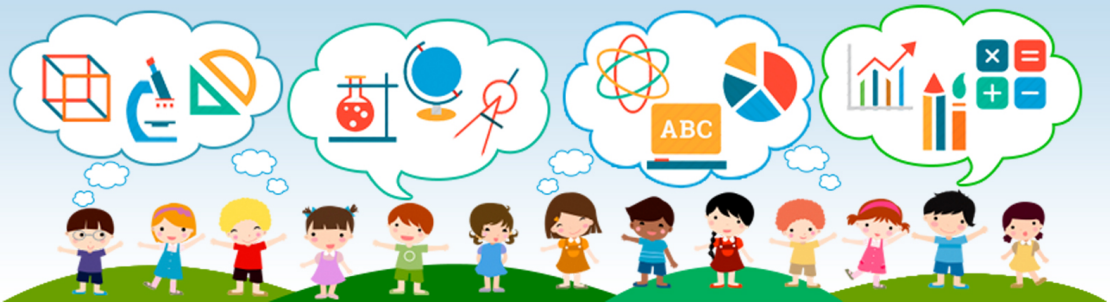

PREVIEW

Please Sign In or Sign Up to download the printable version of this worksheet

f.

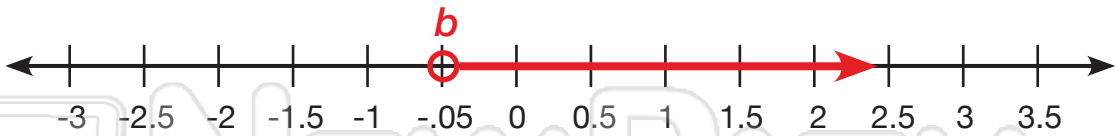

$b > -0.5$

g.

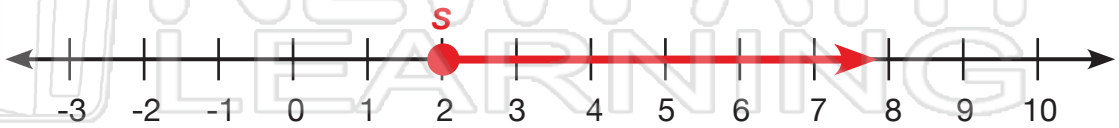

$10 - 8 \leq s$

© Copyright NewPath Learning. All Rights Reserved. Permission is granted for the purchaser to print copies for non-commercial educational purposes only. Visit us at www.NewPathWorksheets.com