Similar Polygons

Math

Name _____ Class _____ Date _____

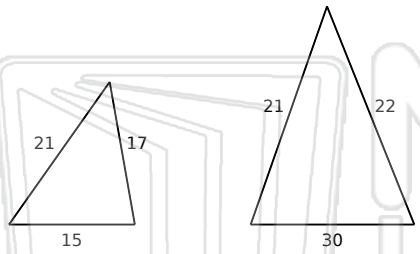

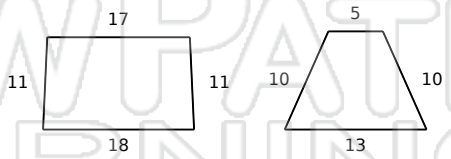

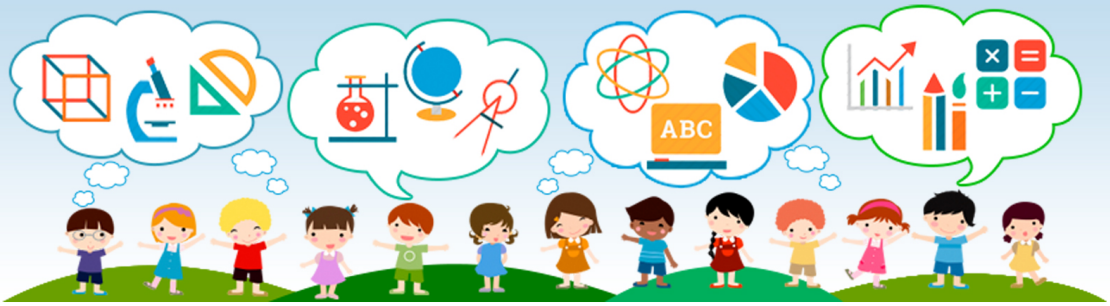

Determine whether the polygons are similar.

5

17

PREVIEW

Please Sign In or Sign Up to download the printable version of this worksheet

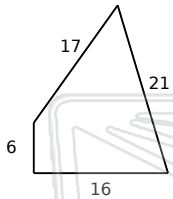

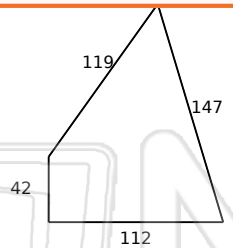

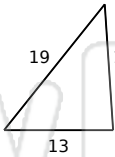

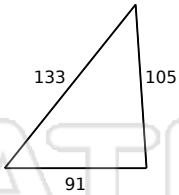

© Copyright NewPath Learning. All Rights Reserved. Permission is granted for the purchaser to print copies for non-commercial educational purposes only. Visit us at www.NewPathWorksheets.com

Similar Polygons - Answer Key

Math

Name _____ Class _____ Date _____

Determine whether the polygons are similar.

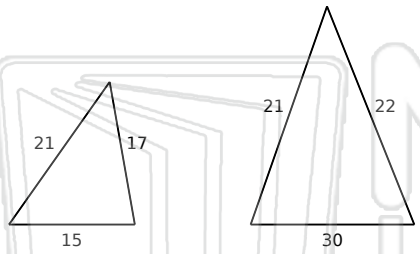

Not Similar

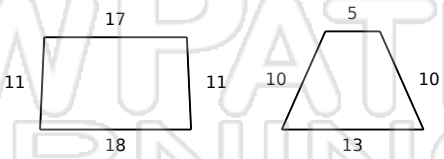

Not Similar

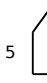

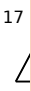

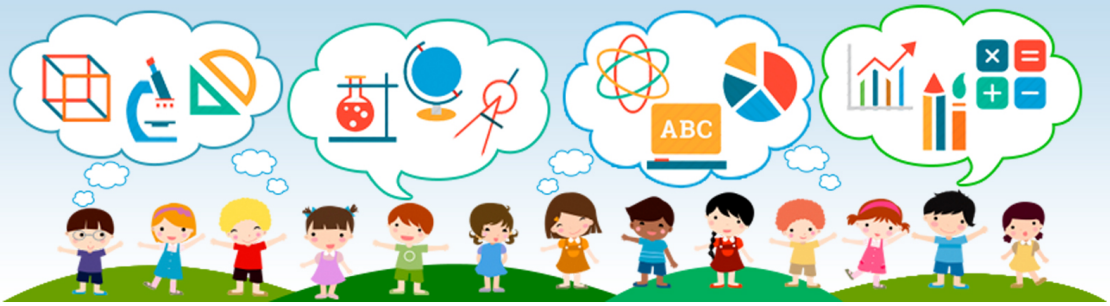

PREVIEW

Please Sign In or Sign Up to download the printable version of this worksheet

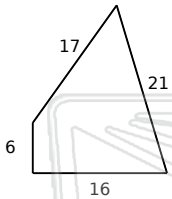

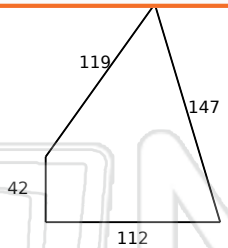

1 : 7

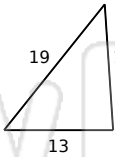

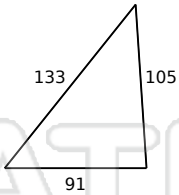

1 : 7

© Copyright NewPath Learning. All Rights Reserved. Permission is granted for the purchaser to print copies for non-commercial educational purposes only. Visit us at www.NewPathWorksheets.com