Using Similar Polygons

Math

Name _____ Class _____ Date _____

Each polygon pair is similar. Find the missing side length.

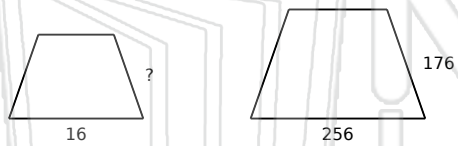

_____

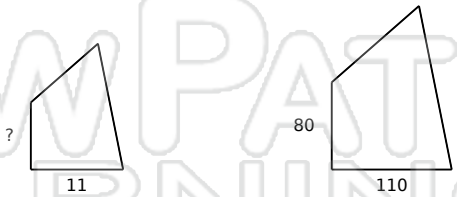

_____

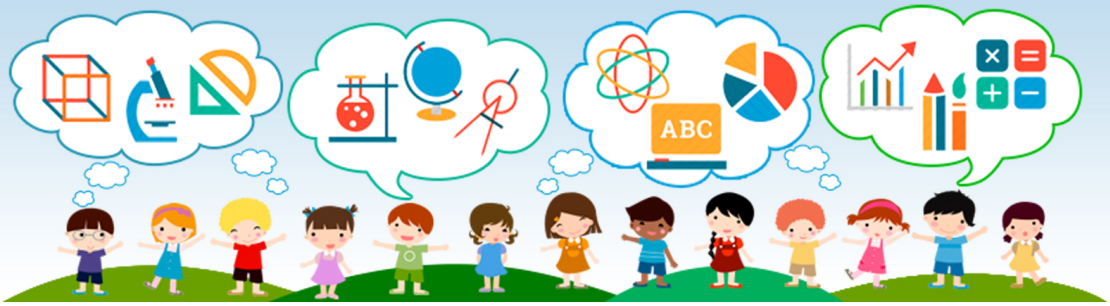

PREVIEW

Please Sign In or Sign Up to download the printable version of this worksheet

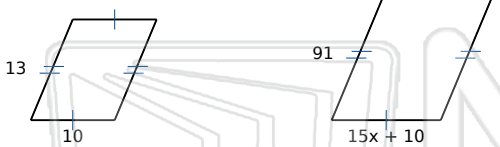

_____

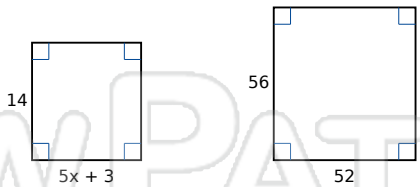

_____

© Copyright NewPath Learning. All Rights Reserved. Permission is granted for the purchaser to print copies for non-commercial educational purposes only. Visit us at www.NewPathWorksheets.com

Using Similar Polygons - Answer Key

Math

Name _____ Class _____ Date _____

Each polygon pair is similar. Find the missing side length.

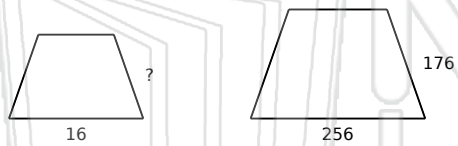

11

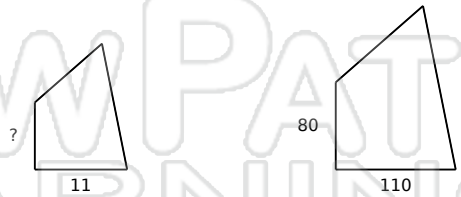

8

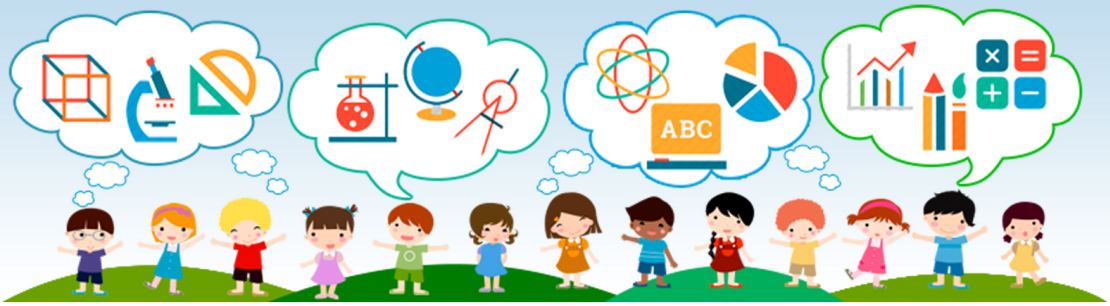

PREVIEW

Please Sign In or Sign Up to download the printable version of this worksheet

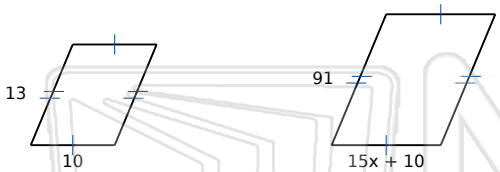

4

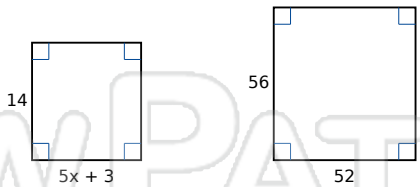

2

© Copyright NewPath Learning. All Rights Reserved. Permission is granted for the purchaser to print copies for non-commercial educational purposes only. Visit us at www.NewPathWorksheets.com