Heavy or Light

Math

Name _____ Date _____

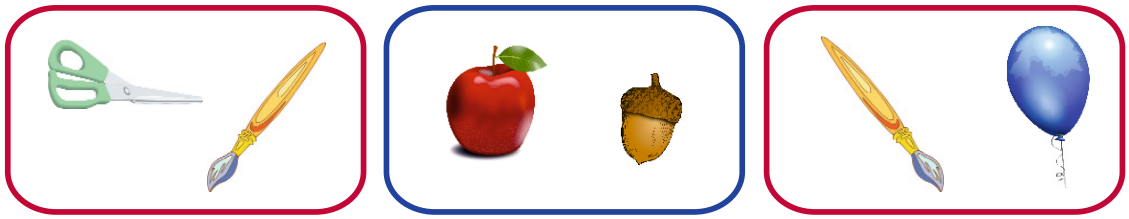

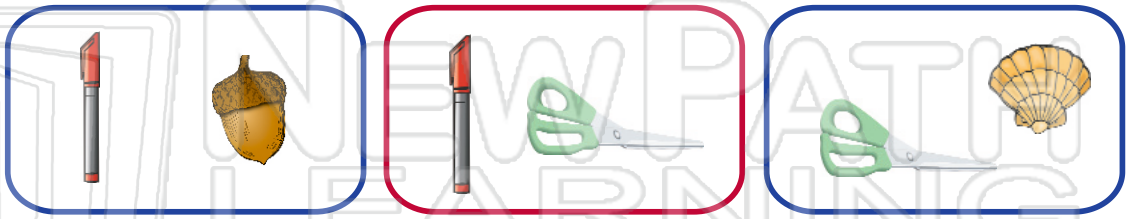

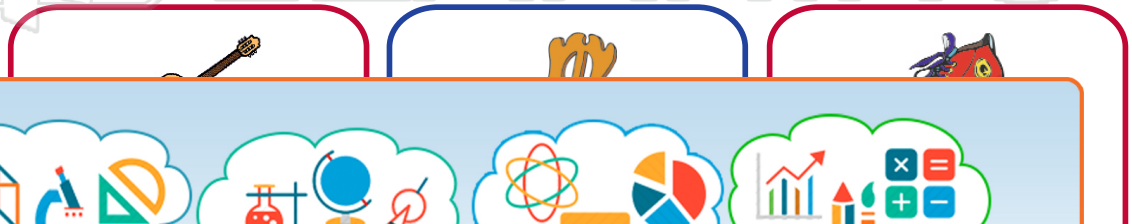

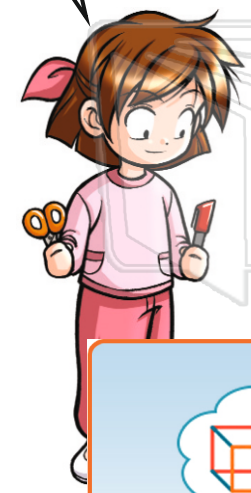

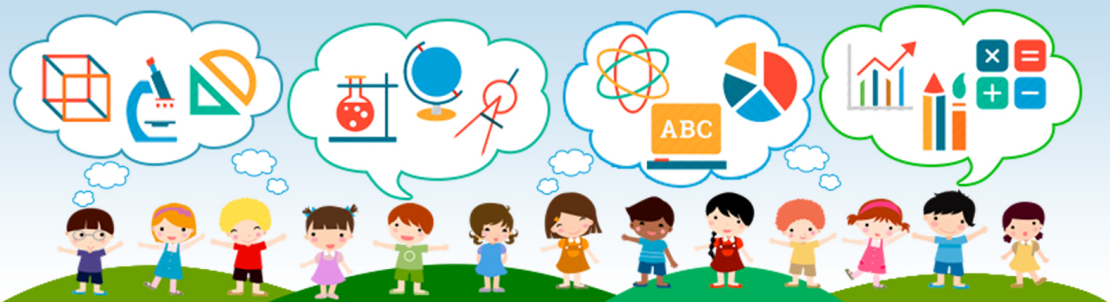

Feel how heavy each item is. Circle the lightest out of each pair.

PREVIEW

Please Sign In or Sign Up to download the printable version of this worksheet

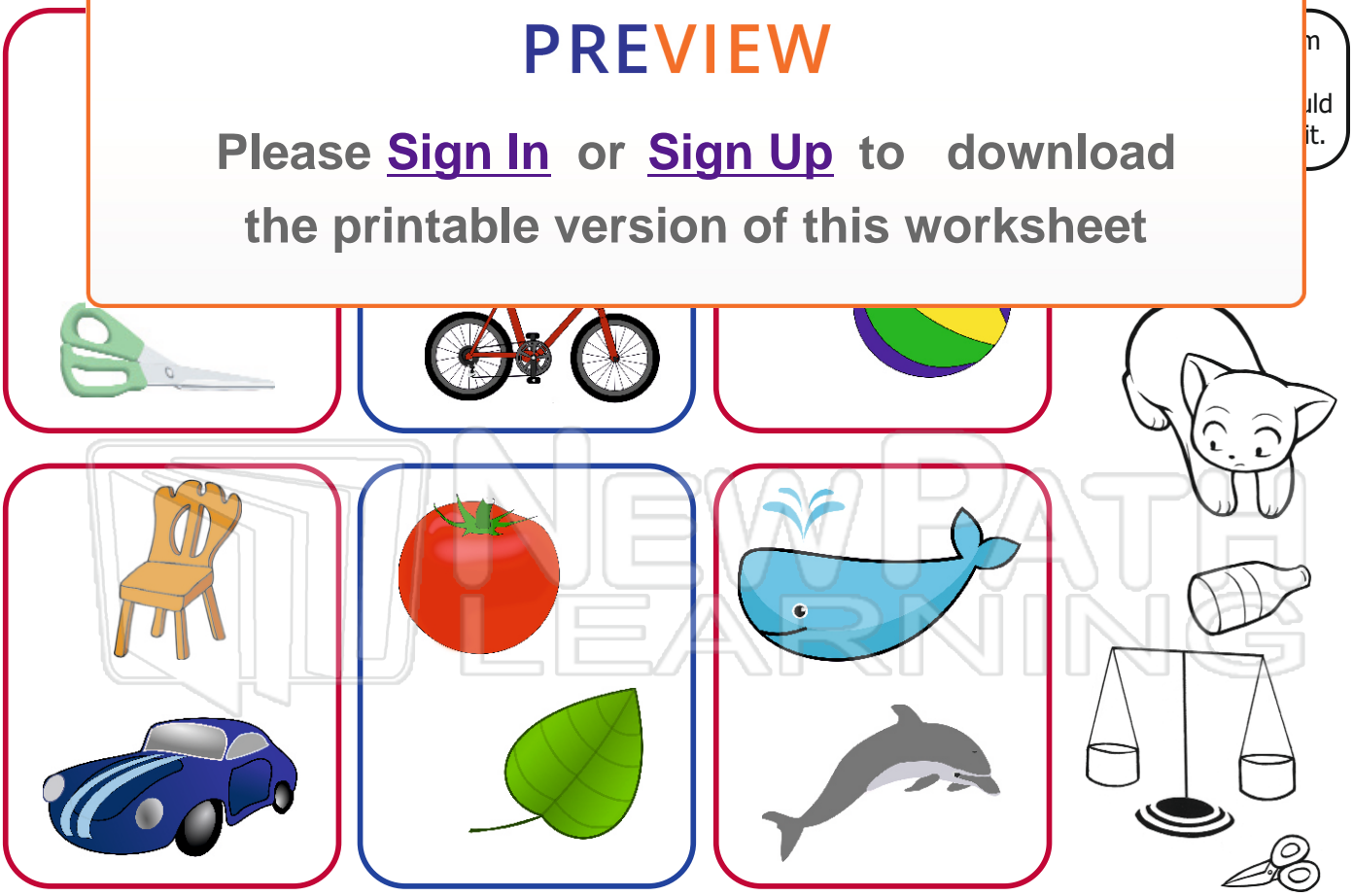

Heavy or Light - Answer Key

Math

Name _____ Date _____

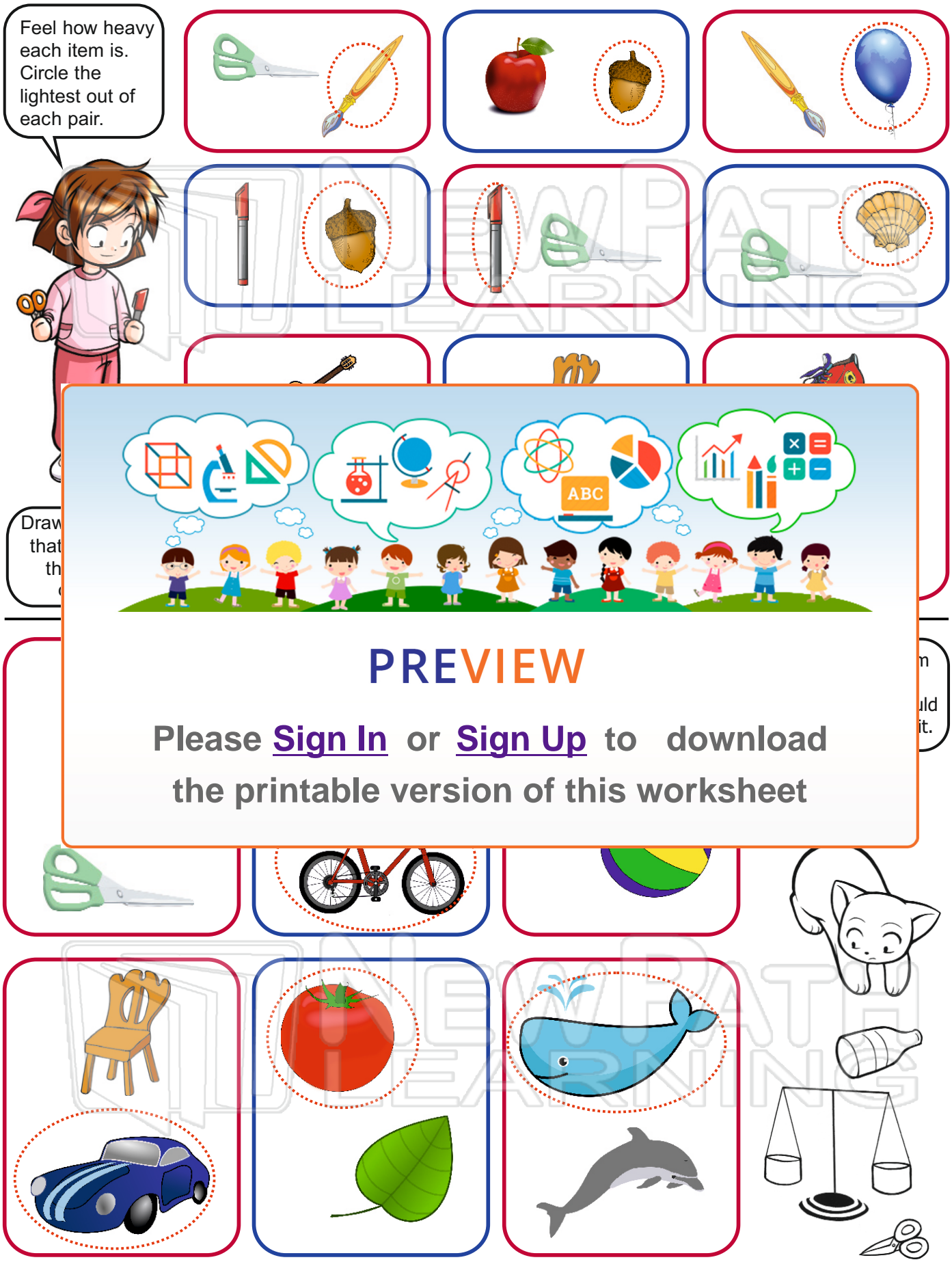

Feel how heavy each item is. Circle the lightest out of each pair.

PREVIEW

Please Sign In or Sign Up to download the printable version of this worksheet