Geography

SS E

Name_____ Class_____ Date_____

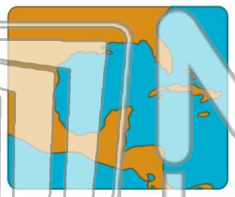

1 This body of water is **south** of the United States and bordered by Cuba and Mexico.

A Pacific Ocean
B Gulf of Mexico
C Indian Ocean
D Amazon River

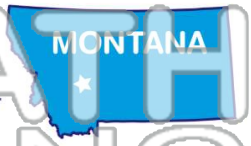

2 This river is the **longest** one in the United States. It flows from Montana to the Mississippi River.

A Amazon River
B Rio Grande
C Missouri River
D Colorado River

3 This **river** forms part of the boundary between the **United States** and **Mexico**.

4 This **northwest river** flows into the Pacific Ocean along the border of Washington and Oregon.

5

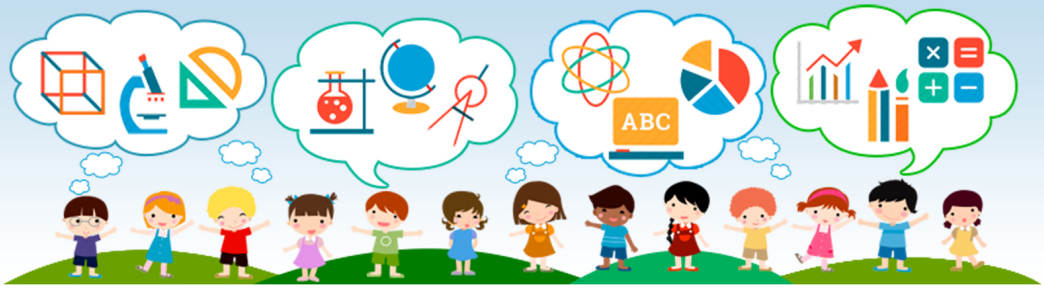

PREVIEW

Please Sign In or Sign Up to download the printable version of this worksheet

7

A Mexico
B Canada
C France
D Brazil

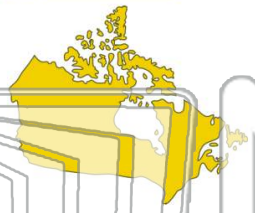

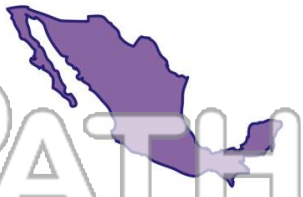

A Canada
B England
C Mexico
D Iceland

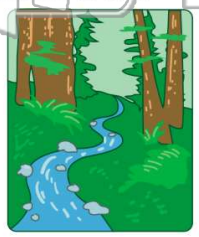

9 A **tributary** is a stream or river that flows into a larger river.

A true
B false

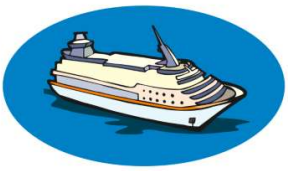

10 A protected place where ships can dock is called a _____.

A portage
B peninsula
C plain
D port

© Copyright NewPath Learning. All Rights Reserved. Permission is granted for the purchaser to print copies for non-commercial educational purposes only. Visit us at www.NewPathWorksheets.com

Geography

SS E

Name_____ Class_____ Date_____

1 This body of water is **south** of the United States and bordered by Cuba and Mexico.

A Pacific Ocean
B Gulf of Mexico
C Indian Ocean
D Amazon River

B

2 This river is the **longest** one in the United States. It flows from Montana to the Mississippi River.

A Amazon River
B Rio Grande
C Missouri River
D Colorado River

C

3 This **river** forms part of the boundary between the **United States** and **Mexico**.

4 This **northwest river** flows into the Pacific Ocean along the border of Washington and Oregon.

A

5

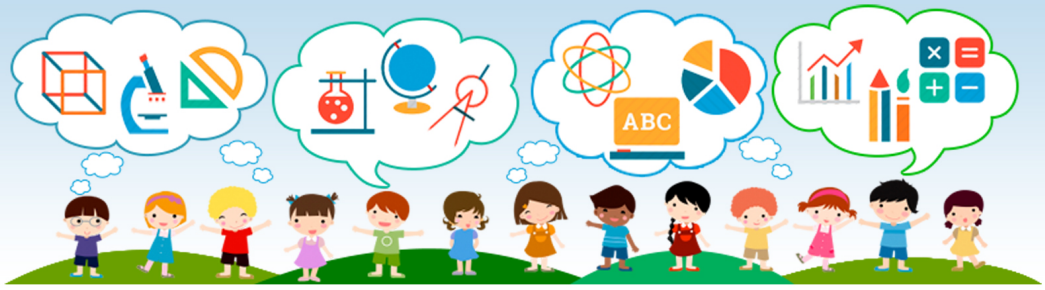

PREVIEW

Please Sign In or Sign Up to download the printable version of this worksheet

B

7

A Mexico
B Canada
C France
D Brazil

B

A Canada
B England
C Mexico
D Iceland

C

9 A **tributary** is a stream or river that flows into a larger river.

A true
B false

A

10 A protected place where ships can dock is called a _____.

A portage
B peninsula
C plain
D port

D

© Copyright NewPath Learning. All Rights Reserved. Permission is granted for the purchaser to print copies for non-commercial educational purposes only. Visit us at www.NewPathWorksheets.com